CETking

MockNiti

MBA CET Slot 1 Paper

For Books Mocks or Classroom / Online Courses Contact Cetking:
Thane – 09930028086, Vashi – 09820377380, Dadar – 09167917984, Andheri – 09833579791, Borivali – 082919 84030, Pune – 09167690141,
Nashik – 08796489499, Nagpur - 7045725232, Aurangabad – 08796489499.
Books and Online Programs: Books Mocks Shortcuts eClasses Workshops
Call 09594938931, 07045094141. Or Buy online directly: https://www.cetking.in/shop/

Direction (1-5): Study the following information carefully and answer the questions given below.

Eight persons A, B, C, D, E, F, G and H are sitting in a straight line such that all of them are facing towards the north, but not necessarily in the same order.

G sits second from one of the ends. Only three persons sit between G and F, who sits second to the left of D. E sits third to the left of B and sits immediate left of H. The number of persons sitting between H and G is the same as the number of persons sitting between E and C. A doesn't sit at any of the extreme ends.

Q1) **How many persons sit between C and H?**

A. As many persons sit between A and H
B. Two
C.As many persons sit between D and E
D. More than three
E. No one

Q2) Who **among the following person sits second to the left of A?**

A. The one who sits immediate left of E
B.D
C.The one who sits third to the left of H
D.B
E. The one who sits immediate left of G

Q3) **If all the persons are made to sit in the alphabetical order from the right end, then how many persons remain unchanged in their position?**

A. One
B. Two
C.Three
D.More than three
E. No one

Q4) **What is the position of F with respect to B?**

A. Immediate left
B. Second to the right
C.Immediate right
D.Fourth to the right
E.Second to the left

Q5) Four **of the following five are alike in a certain way as per the given arrangement and hence form a group. Find the one who doesn't belong to that group.**

A. CE
B.GH
C.AF
D.HF

For Books Mocks or Classroom / Online Courses Contact Cetking:
Thane – 09930028086, Vashi – 09820377380, Dadar – 09167917984, Andheri – 09833579791, Borivali – 082919 84030, Pune – 09167690141, Nashik – 08796489499, Nagpur - 7045725232, Aurangabad – 08796489499.
Books and Online Programs: Books Mocks Shortcuts eClasses Workshops
Call 09594938931, 07045094141. Or Buy online directly: https://www.cetking.in/shop/

E. EB

Q6) Statements:
No toffee is coffee.
No sweet is toffee.

Conclusions:
I. No coffee is sweet.
II. All sweets are coffee.
A. if only conclusion I follows.
B. if only conclusion II follows.
C.if either conclusion I or conclusion II follows.
D.if neither conclusion I nor conclusion II follows.
E.if both conclusion I and conclusion II follow.

Q7) Statements:
All windows are doors.
All entrances are windows.
No gate is a door.

Conclusions:
I. At least some windows are gates.
II. No gate is an entrance.
A.if only conclusion I follows.
B.if only conclusion II follows.
C.if either conclusion I or conclusion II follows.
D.if neither conclusion I nor conclusion II follows.
E.if both conclusion I and conclusion II follow.

Q8) Statements:
All bottles are glasses.
No cup is a glass.

Conclusions:
I. No bottle is a cup.
II. At least some glasses are bottles.
A.if only conclusion I follows.
B.if only conclusion II follows.
C.if either conclusion I or conclusion II follows.
D.if neither conclusion I nor conclusion II follows.
E.if both conclusion I and conclusion II follow.

Q9) Statements :
All frocks are trousers.
No pants are frocks.
Some jackets are pants.

For Books Mocks or Classroom / Online Courses Contact Cetking:
Thane – 09930028086, Vashi – 09820377380, Dadar – 09167917984, Andheri – 09833579791, Borivali – 082919 84030, Pune – 09167690141, Nashik – 08796489499, Nagpur - 7045725232, Aurangabad – 08796489499.
Books and Online Programs: Books Mocks Shortcuts eClasses Workshops
Call 09594938931, 07045094141. Or Buy online directly: https://www.cetking.in/shop/

Conclusions :
I. At least some jackets are frocks.
II. No jacket is a frock.
A.If only conclusion I follows.
B.If only conclusion II follows.
C.If neither conclusion I nor II follows.
D.If both conclusion I and II follows.
E.If either conclusion I or II follows.
Q10) Statements :
All bottles are jugs.
All pans are jugs.
Some jugs are not mugs.

Conclusions :
I. Some bottles are not pans.
II. Some mugs may not be jugs.
A.If only conclusion I follow
B.If only conclusion II follow
C.If neither conclusion I nor conclusion II follows
D.If both the conclusions follow
E.If either conclusion I or conclusion II follows.

Q11) Dog: Rabies:: Mosquito : ?
A. Malaria
B. Sting
C. Death
D. Plague
E. None of these

Q12) Man: Biography:: Nation : ?
A. History B. Leader
C. Story D. Nationalism
E. None of these

Q13) Doctor: Diagnose:: Judge : ?
A. Court B. Punishment C. Lawyer D. Judgement E. None of these
Q14) Flow : River :: Stagnant : ?
A. Rain
B. Stream
C. Pool
D. Canal
E. None of these

Q15) Paw : Cat :: Hoof : ?
A. Lamb
B. Elephant
C. Lion

For Books Mocks or Classroom / Online Courses Contact Cetking:
Thane – 09930028086, Vashi – 09820377380, Dadar – 09167917984, Andheri – 09833579791, Borivali – 082919 84030, Pune – 09167690141, Nashik – 08796489499, Nagpur - 7045725232, Aurangabad – 08796489499.
Books and Online Programs: Books Mocks Shortcuts eClasses Workshops
Call 09594938931, 07045094141. Or Buy online directly: https://www.cetking.in/shop/

D. Horse
E. None of these

Directions(16-20) : Study the following information carefully and answer the questions given beside.
In a certain coded language:

'X + Y' means 'Y is the brother of X'.
'X ? Y' means 'X is the daughter of Y'.
'X ! Y' means 'Y is the sister of X'.
'X / Y' means 'X is the son of Y'.
'X$Y' means 'X is the father of Y'.
'X & Y' means 'X is the mother of Y'

Q16) Which of the following can be derived from the given expression – "B$A!R?E&Y+D"?
A.A?B
B.Y!R
C.A/E
D.D+R
E.All of these

Q17) How is J related to M in the following expression – "M/T$W?Q!J"?
A.Niece
B.Paternal Aunt
C.Maternal Aunt
D.Mother
E.Can't be determined

Q18) Which of the following conclusions cannot be derived from the given expression – "G?K/M$X&S?R"?
A.The number of males and females in the family is equal.
B.R is the paternal uncle of G.
C.R is the son-in-law of M.
D.K is the paternal uncle of S.
E.None of these

Q19) How is M related to V in the expression – "V / F ! D + H $ O ? M"?
A.Paternal Aunt
B.Maternal Aunt
C.Nephew
D.Niece
E.Can't be determined

Q20) How is L related to C in the expression – "K ? D ! C & G + V / L" ?
A.Husband
B.Brother
C.Nephew
D.Wife

For Books Mocks or Classroom / Online Courses Contact Cetking:
Thane – 09930028086, Vashi – 09820377380, Dadar – 09167917984, Andheri – 09833579791, Borivali – 082919 84030, Pune – 09167690141, Nashik – 08796489499, Nagpur - 7045725232, Aurangabad – 08796489499.
Books and Online Programs: Books Mocks Shortcuts eClasses Workshops
Call 09594938931, 07045094141. Or Buy online directly: https://www.cetking.in/shop/

E.None of these

Q21) If A + B means A is the mother of B; A - B means A is the brother B; A % B means A is the father of B and A x B means A is the sister of B, which of the following shows that P is the maternal uncle of Q?
A. Q - N + M x P
B. P + S x N - Q
C. P - M + N x Q
D. Q - S % P
E. none of the above

Q22) Introducing a boy, a girl said, "He is the son of the daughter of the father of my uncle." How is the boy related to the girl?
A. Brother
B. Nephew
C. Uncle
D. Son-in-law
E. Father

Q23) If A is the brother of B; B is the sister of C; and C is the father of D, how D is related to A?
A. Brother
B. Sister
C. Nephew
D. Cannot be determined
E. None of these

Q24) If A + B means A is the brother of B; A - B means A is the sister of B and A x B means A is the father of B. Which of the following means that C is the son of M?
A. M - N x C + F
B. F - C + N x M
C. N + M - F x C
D. M x N - C + F
E. None of these

Q25) It was Sunday on Jan 1, 2006. What was the day of the week Jan 1, 2010?
A.Sunday
B.Saturday
C.Friday
D.Wednesday
E. None of these

Q26) How many times do the hand of a clock coincide in day?
A. 24
B. 26
C. 22
D. 20
E. None of these

For Books Mocks or Classroom / Online Courses Contact Cetking:
Thane – 09930028086, Vashi – 09820377380, Dadar – 09167917984, Andheri – 09833579791, Borivali – 082919 84030, Pune – 09167690141, Nashik – 08796489499, Nagpur - 7045725232, Aurangabad – 08796489499.
Books and Online Programs: Books Mocks Shortcuts eClasses Workshops
Call 09594938931, 07045094141. Or Buy online directly: https://www.cetking.in/shop/

Q27) If TOUR is written as 1234, CLEAR is written as 56784 and SPARE is written as 90847, find the code for CARE

A. 1247

B. 4847

C 5247

D 5847

E. 5483

Q28) CALANDER is coded in a code as CLANAEDR. Find the code for CIRCULAR under the same rule.

A LACANDER

B CRIUCALR

C CLANADER

D. CARDUENR

E. None of these

Q29) If LIGHT is coded as GILTH, find the code for RAINY.

A IARYN

B ARINY

C NAIRY

D RINAY

E. DRAMY

Q30) In a code sign DRLAL is coded as 62014314. How CAMEL is coded ?

A 5315714

B 35729310

C. 5313613

D. None of thes

Q31) In a code language 35796 is written as 44887. Find the code for 46823.

A. 55914

B 57194

C 55934

D 55745

E. 55748

Q32) If the following five words are arranged in alphabetical order, then which word will come in the middle? Electric, Elector, Elect, Election, Electrode

A: Electric

B: Elector

C: Electrode

For Books Mocks or Classroom / Online Courses Contact Cetking:
Thane – 09930028086, Vashi – 09820377380, Dadar – 09167917984, Andheri – 09833579791, Borivali – 082919 84030, Pune – 09167690141, Nashik – 08796489499, Nagpur - 7045725232, Aurangabad – 08796489499.
Books and Online Programs: Books Mocks Shortcuts eClasses Workshops
Call 09594938931, 07045094141. Or Buy online directly: https://www.cetking.in/shop/

D: Elect
E. None of these
Q33) Arrange the given words in the alphabetical order and choose the one that comes at second place. Backing, Banishing, Banking, Barricading, Bathing
A: Bathing
B: Banking
C: Backing
D: Banishing
E. Barricading

Q34): If the following five words are arranged in alphabetical order, then which word will come in the middle? Crude, Cruise, Crumb, Crupper, and Crusade
A: Cruise
B: Crupper
C: Crusade
D: Crumb
E. Crude

Q35) If the following five words are arranged in alphabetical order, then which word will come in the middle? Miniature, Minimalist, Ministerial, Manipulate, and Minority
A B C D E

Q36): If the following five words are arranged in alphabetical order, then which word will come in the middle? Sentence, Sententious, Sentimentally, Sentimentalize, and Sentinel.
A B C D E

Direction (37-41) Eight people J, K, L, M, N, O, P and Q are siting around a circular table, facing the centre, not necessarily in the same order. O is sitting third to the right of M. There is only one person sitting between M and J. There are only three people between J and K. P is an immediate neighbour of J. There are only three people between P and L. N is second to the right of P.

Q37) Which of the following is true regarding the given arrangement?
A. M is an immediate neighbour of K.
B. N is an immediate neighbour of J.
C .P is second to the left of O.
D. There are four people between N and O.
E. None is true

Q38) Who is sitting second to the left of the one who is sitting second to the left of Q?
A. M
B. K
C. N
D. L
E. J

Q39) Four of the following five are alike in a certain way based on their seating positions in the above arrangement and so form a group. Which does not belong to the group?

For Books Mocks or Classroom / Online Courses Contact Cetking:
Thane – 09930028086, Vashi – 09820377380, Dadar – 09167917984, Andheri – 09833579791, Borivali – 082919 84030, Pune – 09167690141, Nashik – 08796489499, Nagpur - 7045725232, Aurangabad – 08796489499.
Books and Online Programs: Books Mocks Shortcuts eClasses Workshops
Call 09594938931, 07045094141. Or Buy online directly: https://www.cetking.in/shop/

A. PQ
B. KL
C. MN
D. QO
E. KO

Q40) What is N's position with respect to K?
A. 2nd to the left
B. 2nd to the right
C. 3rd to the left
D. 3rd to the right
E. 4th to the left

Q41) How many people are sitting between K and P when counted from the right side of K?
A. One
B. Two
C. Three
D. None
E. More than three

Direction (42-46) : Nine persons – Chaya, Dimple, Beena, Ajit, Jaya, Fatima, Gagan, Hemant and Kaushal – are sitting in a straight line facing north, but not necessarily in the same order.

Beena is fourth to the left of Gagan; Fatima is fourth to the right of Chaya and second to the left of Kaushal, who is fifth to the right of Ajit. Dimple is not an immediate neighbour of either Kaushal or Beena. There are only three persons between Jaya and Ajit. Gagan is second to the right of Chaya.

Q42) In which of the following combinations is the third person sitting between the first and the second person?
A. Jaya, Kaushal, Beena
B. Chaya, Hemant, Beena
C. Ajit, Gagan, Chaya
D. Fatima, Gagan, Dimple
E. None of these

Q43) Who among the following sits third to the right of Hemant?
A.Gagan
B.Dimple
C. Jaya
D. Beena
E. None of these

Q44) Who among the following sits third to the left of Jaya?
A. Kaushal
B. Gagan
C. Dimple
D. Beena
E. None of these

For Books Mocks or Classroom / Online Courses Contact Cetking:
Thane – 09930028086, Vashi – 09820377380, Dadar – 09167917984, Andheri – 09833579791, Borivali – 082919 84030, Pune – 09167690141, Nashik – 08796489499, Nagpur - 7045725232, Aurangabad – 08796489499.
Books and Online Programs: Books Mocks Shortcuts eClasses Workshops
Call 09594938931, 07045094141. Or Buy online directly: https://www.cetking.in/shop/

Q45) Who among the following sit at the extreme ends of the line?
A. Ajit, Dimple
B. Hemant, Jaya
C. Kaushal, Beena
D. Chaya, Kaushal
E. None of these

Q46) If Kaushal and Hemant exchange their places, then who among the following sits on the immediate right of Kaushal?
A. Chaya
B. Jaya
C. Beena
D. Ajit
E. None of these

Q47) 127, 131, 139, ?, 151, 157, 163, 167,
(A) 149
(B) 147
(C) 141
(D) 143
(E) None of these

Q48) 2, 12, 36, 80, 150, ?
(A) 250
(B) 252
(C) 200
(D) 270
(E) None of these

Q49) 6, 14, 36, 98, ?
(A) 276
(B) 275
(C) 220
(D) 274
(E) None of these

Q50) 5, 16, 49, 104, ?
(A) 171
(B) 191
(C) 181
(D) 161
(E) None of these

Q51) 8, 7, 11, 12, 14, 17, 17, 22, ?
(A) 27
(B) 20
(C) 24
(D) 22

For Books Mocks or Classroom / Online Courses Contact Cetking:
Thane – 09930028086, Vashi – 09820377380, Dadar – 09167917984, Andheri – 09833579791, Borivali – 082919 84030, Pune – 09167690141, Nashik – 08796489499, Nagpur - 7045725232, Aurangabad – 08796489499.
Books and Online Programs: Books Mocks Shortcuts eClasses Workshops
Call 09594938931, 07045094141. Or Buy online directly: https://www.cetking.in/shop/

(E) None of these

Q52) 2, 6, 12, 20, 30, 42, 56, ?
(A) 61
(B) 64
(C) 70
(D) 72
(E) None of these

Q53) 4, -8, 16, -32, 64, ?
(A) 128
(B) -128
(C) 192
(D) -192
(E) None of these

Q54) 7, 26, 63, 124, 215, 342, ?
(A) 481
(B) 511
(C) 391
(D) 421
(E) None of these

Q55) 1, 6, 13, 22, 33, ?
(A) 44
(B) 45
(C) 46
(D) 47
(E) None of these

Q56) 24, 60, 120, 210, ?
(A) 300
(B) 420
(C) 336
(D) 400
(E) None of these

Q57) SCD, TEF, UGH, ____, WKL
A. CMN
B. UJI
C. VIJ
D. IJT
E. None of these

Q58) FAG, GAF, HAI, IAH, ____
A. JAK
B. HAL
C. HAK

For Books Mocks or Classroom / Online Courses Contact Cetking:
Thane – 09930028086, Vashi – 09820377380, Dadar – 09167917984, Andheri – 09833579791, Borivali – 082919 84030, Pune – 09167690141, Nashik – 08796489499, Nagpur - 7045725232, Aurangabad – 08796489499.
Books and Online Programs: Books Mocks Shortcuts eClasses Workshops
Call 09594938931, 07045094141. Or Buy online directly: https://www.cetking.in/shop/

D. JAI

Direction (59-60) The distance between N and P is 50 m and that between Q and R is 40 m. Q is to the west of R, which is to the east of N at a distance of 70 m. P is to the west or northwest or north of Q.

Q59) If Q is to the south of P, what is the distance between P and Q?
A.40 m
B.35 m
C.80 m
D.20 m
E.None of these

Q60) In which direction is R with respect to P?
A. North
B. East
C. Southeast
D. Either 2 or 3
E. None of these

Q61) P is 9 m to the south of K. K is 5 m to the east of H. H is 4 m to the north of B. L is 3 m west of B. D is 7 m south of L. G is 8 m east of D.

If point Z is 5 m to the west of point P, then what is the distance between B and Z?
A. 8 m
B. 9 m
C. 5 m
D. 2 m
E. 6 m

Q62) P is 9 m to the south of K. K is 5 m to the east of H. H is 4 m to the north of B. L is 3 m west of B. D is 7 m south of L. G is 8 m east of D. [Set 2 Q.2]

How far and in which direction is point K from Point G?
A. 11 m to the south
B .7 m to the north
C. 11 m to the north
D. 7 m to the south
E. 11 m to the west

Q63) The door of B's house faces east. From the back side of his house, B walks straight 50 m. Again he walks 25m after turning to his left, then he turns to his right and walks 50m. Finally he turns towards north and walks 25m and stops.

What is the distance between the starting and the end point?
A. 80 m
B. 100 m
C. 150 m

For Books Mocks or Classroom / Online Courses Contact Cetking:
Thane – 09930028086, Vashi – 09820377380, Dadar – 09167917984, Andheri – 09833579791, Borivali – 082919 84030, Pune – 09167690141, Nashik – 08796489499, Nagpur - 7045725232, Aurangabad – 08796489499.
Books and Online Programs: Books Mocks Shortcuts eClasses Workshops
Call 09594938931, 07045094141. Or Buy online directly: https://www.cetking.in/shop/

D. 120 m
E. None of these

Q64)) One day Ravi left home and cycled 10 km south wards, turned right and cycled 5 km and turned right and cycled 10 km and turned left and cycled 10 km. how many kilometers will he have to cycle to reach his home straight ?
A. 10 km B. 15 km C. 20 km D. 25 km E. None of these
Q65) Kunal walks 10 km towards North. From there he walks 6 km towards South. Then, he walks 3 km towards East. How far and in which direction is he with reference to his starting point?
A. 5 km West B. 7 km West C. 7 km East D. 5 km North-east E. None of these

Q66) Which of the following diagrams indicates the best relation between Travelers, Train and Bus ? Mark E if none of them match

A. 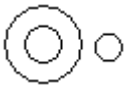
B. 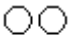
C. 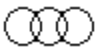
D. 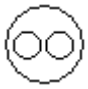

Q67) Which of the following diagrams indicates the best relation between Profit, Dividend and Bonus ? Mark E if none of them match

A. 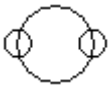
B. 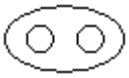
C. 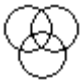
D. 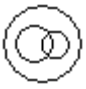

Q68) Which of the following diagrams indicates the best relation between Women, Mothers and Engineers ? Mark E if none of them match

A. 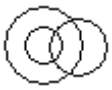
B. 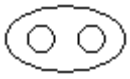
C. 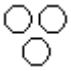
D. 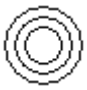

For Books Mocks or Classroom / Online Courses Contact Cetking:
Thane – 09930028086, Vashi – 09820377380, Dadar – 09167917984, Andheri – 09833579791, Borivali – 082919 84030, Pune – 09167690141, Nashik – 08796489499, Nagpur - 7045725232, Aurangabad – 08796489499.
Books and Online Programs: Books Mocks Shortcuts eClasses Workshops
Call 09594938931, 07045094141. Or Buy online directly: https://www.cetking.in/shop/

Q69) Which of the following diagrams indicates the best relation between Factory, Product and Machinery ? Mark E if none of them match

A. 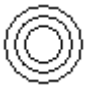

B. 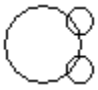

C. 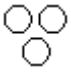

D. 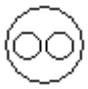

Q70) Which of the following diagrams indicates the best relation between Author, Lawyer and Singer ? Mark E if none of them match

A. 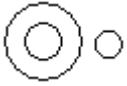

B. 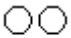

C. 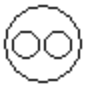

D. 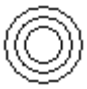

In each of following questions, four words have been given of which three are alike in some way and one is different. find the odd one out. Mark E. if all of them are same.

Q71) A. Banana
B. Mango
C. Cashew
D. Guava

Q72) A.Car
B. Bicycle
C. Motorcycle
D. Jeep

Q73) A. Listen
B. Swim
C. Walk
D. Climb

Q74) A. Screw
B. Hammer
C. Needle
D. Pin

For Books Mocks or Classroom / Online Courses Contact Cetking:
Thane – 09930028086, Vashi – 09820377380, Dadar – 09167917984, Andheri – 09833579791, Borivali – 082919 84030, Pune – 09167690141, Nashik – 08796489499, Nagpur - 7045725232, Aurangabad – 08796489499.
Books and Online Programs: Books Mocks Shortcuts eClasses Workshops
Call 09594938931, 07045094141. Or Buy online directly: https://www.cetking.in/shop/

Q75)A. Gold
B. Silver
C. Carbon
D. Diamond

Direction (76-80) Read following passage carefully and answer the given questions. Mark E if none of the option is correct.
Ever since the dawn of civilization, persons in power have tried to control education .
During the Christian Era, the ecclesiastics controlled the institution of education and diffused among the people the gospel of the Bible and religious teachings.
They taught the poor people to be meek and to earn their bread with the sweat of their brow. while the priests and the landlords. lived in luxury. During the Renaissance, education passed from the clutches of the priests into the hands of the prince. It became more secular. Thus, under the control of the monarch, education began to preach the infallibility of the monarch which meant that the king could do no wrong. With the advent of Industrial Revolution, education no longer remained the privilege of the baron class, but was thrown open to the new rich merchant class. The philosophy in vogue during this period was that of 'Laissez Faire --- restricting the function of the state to merely keeping law and order, while in actual practice the law of the jungle prevailed in the form of free competition and the survival of the fittest.

Q76) During the Christian Era, the institution of the education was controlled by
A. the monarchs
B. the secular leaders of the society
C. the common people
D. the church and the priests

Q77) During the Renaissance, education was controlled by
A. the common people
B. the secular leaders of the society
C. the princes
D. the church and the priests

Q78) Under the control of monarch, education began to preach
A. that kings were gods
B. that the king was infallible
C. that the king, like common man could also do wrong
D. none of the above

Q79) With the advent of Industrial Revolution, education
A. was the sole privilege of the baron class
B. was thrown open to the new rich merchant class
C. was free for the poor
D. none of the above

Q80) The philosophy of 'Laissez Faire' stands for
A. joint control of the means of production by the state and private enterprise
B. individual freedom in the economic field
C. state control of the means of production

For Books Mocks or Classroom / Online Courses Contact Cetking:
Thane – 09930028086, Vashi – 09820377380, Dadar – 09167917984, Andheri – 09833579791, Borivali – 082919 84030, Pune – 09167690141, Nashik – 08796489499, Nagpur - 7045725232, Aurangabad – 08796489499.
Books and Online Programs: Books Mocks Shortcuts eClasses Workshops
Call 09594938931, 07045094141. Or Buy online directly: https://www.cetking.in/shop/

D. restricting the function of the state of merely keeping law and order

Direction (81-86) Read the following passages carefully and choose the best answer to each of the questions out of the several alternatives:
The group of tired dusty riders arrived at a fork in the road. Their leader immediately sprang to the ground after first throwing his rein to one of the others, and began to examine minutely the sandy track,
The problem was simple; if the fleeing enemy had taken the left turning, there remained little hope of catching them, since he knew that it led back to a small settlement of native huts where they should be sheltered by the friendly inhabitants. If, on the other hand, they had branched to the right, they would have before them the open desert, not a flat expanse of sand such as they had just crossed, but a country broken by a series of ridges, behind any of which a whole army could hide.
He turned to his companions to see if he could read any solution in their faces. But they were too occupied by their aching limbs and several were taking a quick drink from the flasks which hung at their belts. He realized every minute's delay lessened their chances of overtaking their adversaries. So, with a rapid glance at the sun, he jumped once more into the saddle and with his whip indicated the way they were to go.

Q81) Why did the leader look at the sun?
A) To estimate what daylight still remained
B) He sent a silent prayer to the sun - god to show the way
C) To estimate chances of their overtaking their adversaries
D) To estimate their position in the desert

Q82) What, if any, was the difference in the nature of the terrain they had already traversed and the one lying ahead?
A) The country - side already traversed was ups and downs
B) There was hardly any difference as it was a vast expanse of unending desert
C) The terrain hitherto was dusty and tiring, the road ahead led back to a habitation
D) What they had crossed was a flat expanse of sand and what they lay ahead to the right was a series of ridges of sand

Q83) What difficulties did they expect if they took the branch to the right?
A) The open desert ahead promised no oasis to shelter them at night
B) They were absolutely in the dark about what they lay ahead of them
C) Ahead lay a country full of ridges of sand providing cover to the fleeing enemy
D) They would have before them the open desert obstructing pursuit

Q84) What was the aim of the group of riders?
A)They were fleeing from a pursuing enemy
B) They had a small settlement of native huts as their goal
C) They were exploring a desert
D) They were pursuing a fleeing enemy

Q85) What difficulties did the pursuers expect if they took to the left hand track?
A) It led through a trackless expanse of unending desert
B) It led to a settlement where the residents would surely shelter the enemy they were after

For Books Mocks or Classroom / Online Courses Contact Cetking:
Thane – 09930028086, Vashi – 09820377380, Dadar – 09167917984, Andheri – 09833579791, Borivali – 082919 84030, Pune – 09167690141, Nashik – 08796489499, Nagpur - 7045725232, Aurangabad – 08796489499.
Books and Online Programs: Books Mocks Shortcuts eClasses Workshops
Call 09594938931, 07045094141. Or Buy online directly: https://www.cetking.in/shop/

C) The settlement it led to was hostile to them
D) The leader anticipated a possible revolt among his followers, foot - sore, dust covered and tired as they already were

Q86) Where and why did they stop?
A) At a fork in the road to examine the sandy track for foot - prints of the fleeing enemy
B) At the huts of some friendly inhabitants in order to rest their weary limbs
C) At a three - way crossing where the leader wanted to study the position of the sun in the sky
D) At a fork in the road in order to decide whether they should turn left or right

Q87) You must ensure the correctness of the information before_____ to conclusion.
A) drawing
B) enabling
C) leaning
D) jumping
E) examining

Q88) The flood water _____ agricultural fields and entered houses in several parts of the state.
A) Bargained
B) Restricts
C) Inundated
D) Groove
E) Clustered

Q89) Select the most appropriate synonym of the given word.
Fleeting
A) Transient
B) Transparent
C) Tranquil
D) Tepid
E) None of these

Q90) Select the most appropriate synonym of the given word.
Guile
A) Honest
B) Hot
C) Chicanery
D) Charming
E) None of these

Q91) Select the most appropriate antonym of the given word.
Unholy
A) Pity
B) Impious
C) Pave
D) Venerate

For Books Mocks or Classroom / Online Courses Contact Cetking:
Thane – 09930028086, Vashi – 09820377380, Dadar – 09167917984, Andheri – 09833579791, Borivali – 082919 84030, Pune – 09167690141, Nashik – 08796489499, Nagpur - 7045725232, Aurangabad – 08796489499.
Books and Online Programs: Books Mocks Shortcuts eClasses Workshops
Call 09594938931, 07045094141. Or Buy online directly: https://www.cetking.in/shop/

E) None of these

Q92) Select the most appropriate antonym of the given word.
Lax
A) Firm
B) Careless
C) Loot
D) Fiction...
E) None of these

Q93) Select the wrongly spelt word.
A) dangerous
B) skillful
C) beautiful
D) vaccum
E) None of these

Q94) . Select the wrongly spelt word.
A) knoty
B) haughty
C) vagabond
D) yolk
E) None of these

Direction (95-97) Find synonyms of following words
Q95) Scorn
(A) Praise
(B) Bias
(C) Despise
(D) Concise
E) None of these

Q96) Camouflage
(A) Disguise
(B) Cover
(C) Demonstrate
(D) Fabric
E) None of these

Q97) Yearn
(A) Despise
(B) Crave
(C) Confront
(D) Deny
E) None of these

For Books Mocks or Classroom / Online Courses Contact Cetking:
Thane – 09930028086, Vashi – 09820377380, Dadar – 09167917984, Andheri – 09833579791, Borivali – 082919 84030, Pune – 09167690141, Nashik – 08796489499, Nagpur - 7045725232, Aurangabad – 08796489499.
Books and Online Programs: Books Mocks Shortcuts eClasses Workshops
Call 09594938931, 07045094141. Or Buy online directly: https://www.cetking.in/shop/

Direction (98-99) Find the antonyms of following words
Q98) Propensity
(A) Relentless
(B) Stagnation
(C) Forecast
(D) Disinclination
E) None of these

Q99) Encomium
(A) Hyper-criticism
(B) Diffidence
(C) Unethical
(D) Meager
E) None of these

Direction (100-105) Select the most appropriate meaning of the given phrase/idiom.
Q100) **Dance to someone's tune**
(A) Argue with others on petty matters
(B) Delay in making a decision
(C) Do what others want you to do
(D) Be engaged in an energetic activity
Q101) **Leave no stone unturned**
(A) Try everything possible
(B) Leave the path halfway
(C) Not make enough efforts
(D) Turn everything upside down
Q102) **Throw in the towel**
(A) Think of a solution
(B) Face the situation
(C) Drop something
(D) Admit defeat
Q103) **To air dirty linen in public**
(A) To hang out clothes in the open
(B) To stand up and fight
(C) To discuss private affairs in public
(D) To continue to complain
Q104) **Tit for tat**
(A) To reward people for the good done
(B) To do harm as done to you
(C) To make someone angry
(D) To take advantage of someone
Q105) **Bite your tongue**
(A) Be impossible to be understood
(B) Get bruises in the mouth

For Books Mocks or Classroom / Online Courses Contact Cetking:
Thane – 09930028086, Vashi – 09820377380, Dadar – 09167917984, Andheri – 09833579791, Borivali – 082919 84030, Pune – 09167690141, Nashik – 08796489499, Nagpur - 7045725232, Aurangabad – 08796489499.
Books and Online Programs: Books Mocks Shortcuts eClasses Workshops
Call 09594938931, 07045094141. Or Buy online directly: https://www.cetking.in/shop/

(C) Talk for a long time
(D) Stop yourself from saying something
Direction (106-110) Out of the four alternatives, choose the one which can be substituted for the given word/sentences.
Q106) Medicine given to counteract poison
(A) Antiseptic
(B) Antidote
(C) Antibiotic
(D) Anti fungal
Q107) Person who files a suit
(A) Accuse
(B) Plaintiff
(C) Suitor
(D) Charger
Q108) A person who abstains completely from alcoholic drinks
(A) Incriminatory
(B) Subjunctive
(C) Derelict
(D) Teetotaller
Q109) The practice of having many wives
(A) Polyandry
(B) Polygamy
(C) Calligraphy
(D) Bigamy
Q110) One who is not likely to be easily pleased
(A) Fastidious
(B) Fatalist
(C) Communist
(D) Infallible

Direction (111-120) : In the following questions, choose the part grammatically incorrect from the sentence. Mark E if there is more than one error
Q111) Judge in him prevailed upon the father and he sentenced his son to death.
(A) Judge in him
(B) Prevailed upon the father
(C) And he sentenced his son to death
(D) No error
Q112) Nine-tenths of the pillar have rotted away.
(A) Nine-tenths
(B) Of the pillar
(C) Have rotted away
(D) No error
Q113) The conversation we are having is completely out of the main topic.
(A) The conversation
(B) We are having is completely

For Books Mocks or Classroom / Online Courses Contact Cetking:
Thane – 09930028086, Vashi – 09820377380, Dadar – 09167917984, Andheri – 09833579791, Borivali – 082919 84030, Pune – 09167690141, Nashik – 08796489499, Nagpur - 7045725232, Aurangabad – 08796489499.
Books and Online Programs: Books Mocks Shortcuts eClasses Workshops
Call 09594938931, 07045094141. Or Buy online directly: https://www.cetking.in/shop/

(C) Out of the main topic
(D) No error
Q114) Our efforts are aimed to bring about a reconciliation.
(A) Our efforts are
(B) Aimed to bring about
(C) A reconciliation
(D) No error
Q115) Ghana, Nigeria and Gambia each have parts to play in the development of Africa.
(A) Ghana, Nigeria and Gambia
(B) Each have parts to play
(C) In the development of Africa
(D) No error
Q116) He is a university professor but of his three sons neither has any merit.
(A) He is a university professor
(B) But of his three sons
(C) Neither has any merit
(D) No error
Q117) After knowing truth, they took the right decision in the matter.
(A) After knowing truth
(B) They took the right decision
(C) In the matter
(D) No error
Q118) It is time you decide on your next course of action.
(A) It is time you
(B) Decide on your next
(C) Course of action
(D) No error

Q119) He who has suffered most for the cause let him speak.
(A) He who has suffered most
(B) For the cause
(C) Let him speak
(D) No error
Q120) A cup of coffee is an excellent complement to smoked salmon.
(A) A cup of coffee
(B) Is an excellent complement
(C) To smoked salmon
(D) No error
Direction (121-125) : In the following questions, out of the four alternatives, one word is correctly spelt. Find the correctly spelt word.
Q121) (A) Persecution
(B) Pursecution
(C) Presecution
(D) Persecusion

Q122) (A) Lisense
(B) License
(C) Lycense
(D) Lisence
Q123) (A) Irelevent
(B) Irrelevent
(C) Irrelevant
(D) Irelevant
Q124) (A) Allineate
(B) Alienate
(C) Alienatte
(D) Allienate
Q125) (A) Concede
(B) Conceed
(C) Consede
(D) Conseed
Q126) A builder appoints three construction workers Akash, Sunil and Rakesh on one of his sites. They take 20, 30 and 60 days respectively to do a piece of work. How many days will it take Akash to complete the entire work if he is assisted by Sunil and Rakesh every third day?
A.10 days
B.15 days
C. 25 days
D. 30 days
E. 45 days
Q127) To complete a piece of work, Samir takes 6 days and Tanvir takes 8 days alone respectively. Samir and Tanvir took Rs.2400 to do this work. When Amir joined them, the work was done in 3 days. What amount was paid to Amir?

A. Rs. 300
B. Rs. 400
C. Rs. 800
D. Rs. 500
E. Rs. 100

Q128) . Dev completed the school project in 20 days. How many days will Arun take to complete the same work if he is 25% more efficient than Dev?

A. 10 days
B. 12 days
C. 16 days
D. 15 days
E. 5 days

Q129) Time taken by A to finish a piece of work is twice the time taken B and thrice the time taken by C. If all three of them work together, it takes them 2 days to complete the entire work. How much work was done by B alone?

A. 2 days
B. 6 days
C. 3 days
D. 5 days
E. Cannot be determined

For Books Mocks or Classroom / Online Courses Contact Cetking:
Thane – 09930028086, Vashi – 09820377380, Dadar – 09167917984, Andheri – 09833579791, Borivali – 082919 84030, Pune – 09167690141, Nashik – 08796489499, Nagpur - 7045725232, Aurangabad – 08796489499.
Books and Online Programs: Books Mocks Shortcuts eClasses Workshops
Call 09594938931, 07045094141. Or Buy online directly: https://www.cetking.in/shop/

Q130) Sonal and Preeti started working on a project and they can complete the project in 30 days. Sonal worked for 16 days and Preeti completed the remaining work in 44 days. How many days would Preeti have taken to complete the entire project all by herself?

A. 20 days
B. 25 days
C. 55 days
D. 46 days
E. 60 days

Q131) Ram and Shyam are standing at two ends of a room with a width of 30 m. They start walking towards each other along the width of the room with a Speed of 2 m/s and 1 m/s, respectively. Find the total distance travelled by Ram when he meets Shyam for the third time.

A. 110 m
B. 112 m
C. 120 m
D. 100 m
E. None

Q132) A man decided to cover a distance of 6 km in 84 minutes. He decided to cover two thirds of the distance at 4 km / hr and the remaining at some different speed. Find the speed after the two third distance has been covered.

A. 5 kmph
B. 7 kmph
C. 9 kmph
D. 3 kmph
E. E. None of these

Q133) . While going to office, Ramesh travels at a speed of 30 kmph and on his way back, he travels at a speed of 45 kmph. What is his average speed of the whole journey?

A. 45 kmph
B. 36 kmph
C. 32 kmph
D. 42 kmph
E. E. None of these

Q134) In a library, the ratio of number of story books to that of non-story books was 4:3 and total number of story books was 1248. When some more story books were bought, the ratio became 5:3. Find the number of story books bought.

A. 312
B. 321
C. 936
D. 1560
E. None of these

Q135) Rs. 8400 is divided among A, B, C and D in such a way that the shares of A and B, B and C, and C and D are in the ratios of 2:3, 4:5 and 6:7 respectively. The share of A is

For Books Mocks or Classroom / Online Courses Contact Cetking:
Thane – 09930028086, Vashi – 09820377380, Dadar – 09167917984, Andheri – 09833579791, Borivali – 082919 84030, Pune – 09167690141, Nashik – 08796489499, Nagpur - 7045725232, Aurangabad – 08796489499.
Books and Online Programs: Books Mocks Shortcuts eClasses Workshops
Call 09594938931, 07045094141. Or Buy online directly: https://www.cetking.in/shop/

A. Rs. 1280
B. Rs. 8400
C. Rs. 8210
D. Rs. 1320
E. None of these

Q136) The ratio of the present age of father to that of son is 7:2. After 10 years their ages will be in the ratio of 9:4. The present ages of the father is

A. 35 years
B. 40 years
C. 30 years
D. 25 years
E. None of these

Q137) Price of each article of type P, Q, and R is Rs. 300, Rs. 180 and Rs. 120 respectively. Suresh buys articles of each type in the ratio 3:2:3 in Rs. 6480. How many articles of type Q did he purchase?

A. 8
B. 14
C. 20
D. None of the above
E. None of these

Q138) Ajay and Raj together have Rs. 1050. On taking Rs. 150 from Ajay, Ajay will have same amount as what Raj had earlier. Find the ratio of amounts with Ajay and Raj initially.

A. 3:4
B. 7:1
C. 1:3
D. 4:3
E. None of these

Q139)
Age of Umesh will be 4 times the age of Reena in 6 years from today. If ages of Umesh and Mahesh are 7 times and 6 times the age of Reena respectively, what is present age of Umesh?

A. 64 years
B. 30 years
C. 48 years
D. 42 years
E. None of these

Q140) Rohan's age is five times Ajay's and seven-eighteenth of Meena's age. The sum of the ages of all three of them is 132 years. How much younger is Ajay to Meena?

For Books Mocks or Classroom / Online Courses Contact Cetking:
Thane – 09930028086, Vashi – 09820377380, Dadar – 09167917984, Andheri – 09833579791, Borivali – 082919 84030, Pune – 09167690141, Nashik – 08796489499, Nagpur - 7045725232, Aurangabad – 08796489499.
Books and Online Programs: Books Mocks Shortcuts eClasses Workshops
Call 09594938931, 07045094141. Or Buy online directly: https://www.cetking.in/shop/

A. 56 years
B. 83 years
C. 27 years
D. Cannot be determined

Q141) The average age of 10 students and their teacher is 15 years. The average age of the first seven students is 15 yr and that of the last three is 11 yr. What is the teacher's age?

A. 33 years
B. 30 years
C. 27 years
D. 24 years
E. None of these

Q142) Ram and Shyam's average age is 65 years. The average age of Ram, Shyam and John is 53 years. What is the age of John?

A. 29 years
B. 31 years
C. 59 years
D. 45 years
E. None of these

Q143) The present ages of Aman and Nina are 59 and 37 years, respectively. What was the ratio of the ages of Nina and Aman 13 years ago?

A. 3:2
B. 46:25
C. 12:23
D. 8:3
E. None of these

Q144) If the sum two numbers is 31 and their product is 240, then find the absolute difference between the numbers.

A. 1
B. 3
C. 4
D. 5
E. None of these

Q145) The sum of squares of three numbers is 138 and the sum of their products taken two at a time is 131. Find their sum.

For Books Mocks or Classroom / Online Courses Contact Cetking:
Thane – 09930028086, Vashi – 09820377380, Dadar – 09167917984, Andheri – 09833579791, Borivali – 082919 84030, Pune – 09167690141, Nashik – 08796489499, Nagpur - 7045725232, Aurangabad – 08796489499.
Books and Online Programs: Books Mocks Shortcuts eClasses Workshops
Call 09594938931, 07045094141. Or Buy online directly: https://www.cetking.in/shop/

A. 35
B. 42
C. 20
D.18
E. None of these

Q146) The average of 3 consecutive even numbers is 18, find the largest of these numbers.

A. 15
B. 16
C. 20
D. 26
E. None of these

Q147) . 5 times a positive number is less than its square by 24. What is the integer?
A. 5
B. 8
C. 7.5
D. 9
E. None of these

Q148) The sum of numerator and denominator of a fraction is 30. If 2 is added to numerator and 2 is subtracted from denominator, then it becomes 2/3. Find the fraction.

A. 1/2
B. 1/3
C. 2/3
D. 1/4
E. None of these

Q149) . The difference between two numbers is 1550. If 8 % of one number is 10 % of the other number, then find the two numbers

A. 4973, 6523
B. 5450, 7000
C. 6200, 7750
D. 6500, 4950
E. None of these

Q150) Two numbers P and Q are such that, the sum of 2 % of P and Sum of 2 % of Q is two-third of the sum of 2 % of P and 6 % of Q. Find the ratio of P and Q.

A. 2 : 5
B. 3 : 1
C. 1 : 4
D. 5 : 1
E. None of these

For Books Mocks or Classroom / Online Courses Contact Cetking:
Thane – 09930028086, Vashi – 09820377380, Dadar – 09167917984, Andheri – 09833579791, Borivali – 082919 84030, Pune – 09167690141, Nashik – 08796489499, Nagpur - 7045725232, Aurangabad – 08796489499.
Books and Online Programs: Books Mocks Shortcuts eClasses Workshops
Call 09594938931, 07045094141. Or Buy online directly: https://www.cetking.in/shop/

Q151) . 50 % of a number is 18 less than two-third of that number. Find the number.

A. 123
B. 119
C. 115
D. 108

Q152) Suresh borrows Rs. 10,000 for 2 years at 4 % p.a. simple interest. He lends it to Ramesh at 6 % p.a. for 2 years. Find his gain in this transaction per year.

A. Rs. 150
B. Rs. 200
C. Rs. 400
D. Rs. 450
E. None of these

Q153) At what rate percent per annum will sum of money double in 20 years?

A. 1.2 %
B. 2 %
C. 4 %
D. 5 %
E. None of these

Q154) The population of a city increases 5 % annually but decreases by ¼ % due to emigration. Find the net increase in percent in 3 years.

A. 8.63 %
B. 11.89 %
C. 13.25 %
D. 14.93 %
E. None of these

Q155) A shopkeeper sells an article for Rs. 200 with a loss of Rs. 20 %. Find the cost price of the article.

A. 220
B. 250
C. 280
D. 260
E. None of these

Q156) . A trader expects a gain of 15 % on his cost price. If in a week his sale is of Rs. 580, then what is his profit?

A. 75.65
B. 73.26

For Books Mocks or Classroom / Online Courses Contact Cetking:
Thane – 09930028086, Vashi – 09820377380, Dadar – 09167917984, Andheri – 09833579791, Borivali – 082919 84030, Pune – 09167690141, Nashik – 08796489499, Nagpur - 7045725232, Aurangabad – 08796489499.
Books and Online Programs: Books Mocks Shortcuts eClasses Workshops
Call 09594938931, 07045094141. Or Buy online directly: https://www.cetking.in/shop/

C. 72.50
D. 70.78
E. None of these

Q157) If a boy sells a book for Rs. 450 he gets a loss of 10 %, then find cost price. To gain 10 %, what should be the selling price?

A. 400, 500
B. 550, 600
C. 500, 550
D. 475, 525
E. None of these

Q158) . A merchant sells 30 metres of cloth and gains selling price of 10 metres. Find the gain percent.

A. 15 %
B. 25 %
C. 50 %
D. 75%
E. None of these

Q159) Find the value of $^{50}P_2$

A. 4500
B. 3260
C. 2450
D. 1470
E. None of these

Q160) How many words can be formed by using letters of the word 'DELHI'?

A. 50
B. 72
C. 85
D. 120
E. None of these

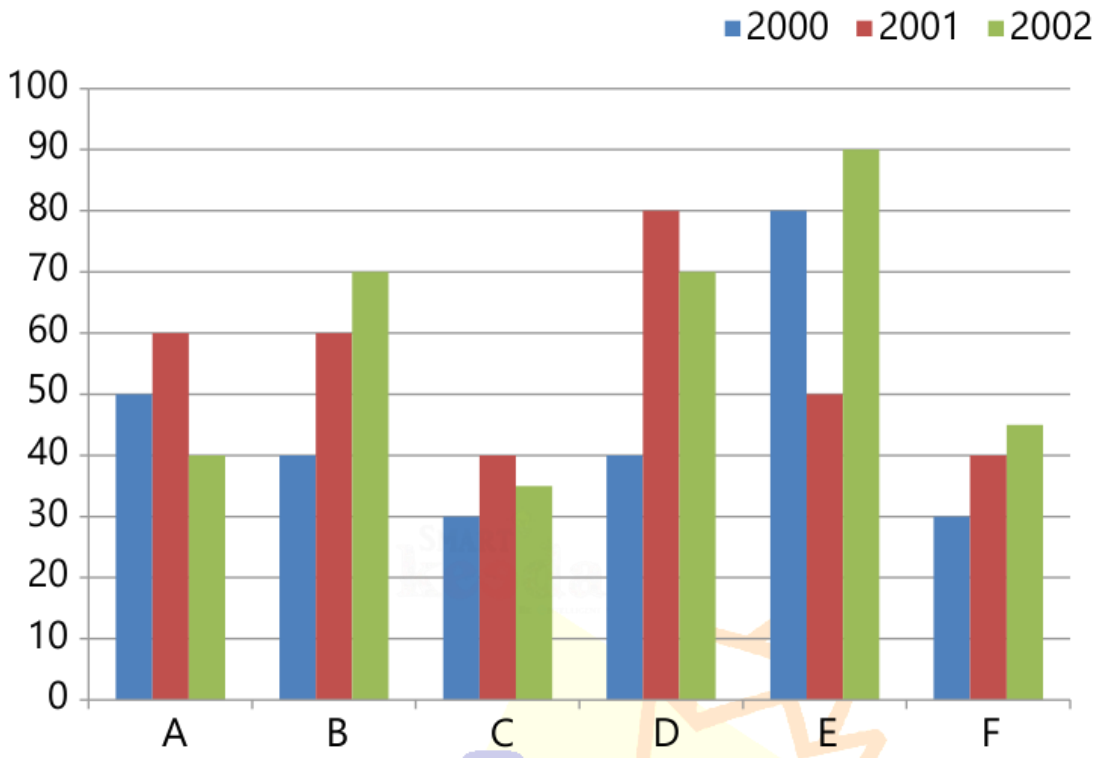

Direction (161-165) : Directions: Study the following graph carefully & answer the questions given below it.

Production of Steel (in lakh tonnes) by different companies
for three consecutive years 2000, 2001, 2002

For Books Mocks or Classroom / Online Courses Contact Cetking:
Thane – 09930028086, Vashi – 09820377380, Dadar – 09167917984, Andheri – 09833579791, Borivali – 082919 84030, Pune – 09167690141, Nashik – 08796489499, Nagpur - 7045725232, Aurangabad – 08796489499.
Books and Online Programs: Books Mocks Shortcuts eClasses Workshops
Call 09594938931, 07045094141. Or Buy online directly: https://www.cetking.in/shop/

Q161) Minimum production and maximum production of how many companies is in the ratio 2 : 3?
A.1
B.2
C.3
D. Can't be determined
E. None of these
Q162) What is the difference of average production of 2001 & 2002 in lakh tonnes?
A.2
B.3.3
C.4.5
D.5
E .None of these
Q163) Total production of A type company is what percentage of total production of E type company?
A.66.5
B.67.3
C.68.18
D.70.4
E. None of these
Q164) Average production of A, D & E is approximately how much percentage of average production of B, C & F ?
A.121%
B.144%
C.134%

D.164.3%
E. None of these
Q165) What is the approximate average of three highest productive (who has maximum production) companies in lakh tonnes?
A.125
B.165
C.185
D.193
E. None of these

Directions(166-170) : Study the following graph carefully & answer the questions given below it.

Value of imports and exports by company
over the years (The value are in crore)

Import

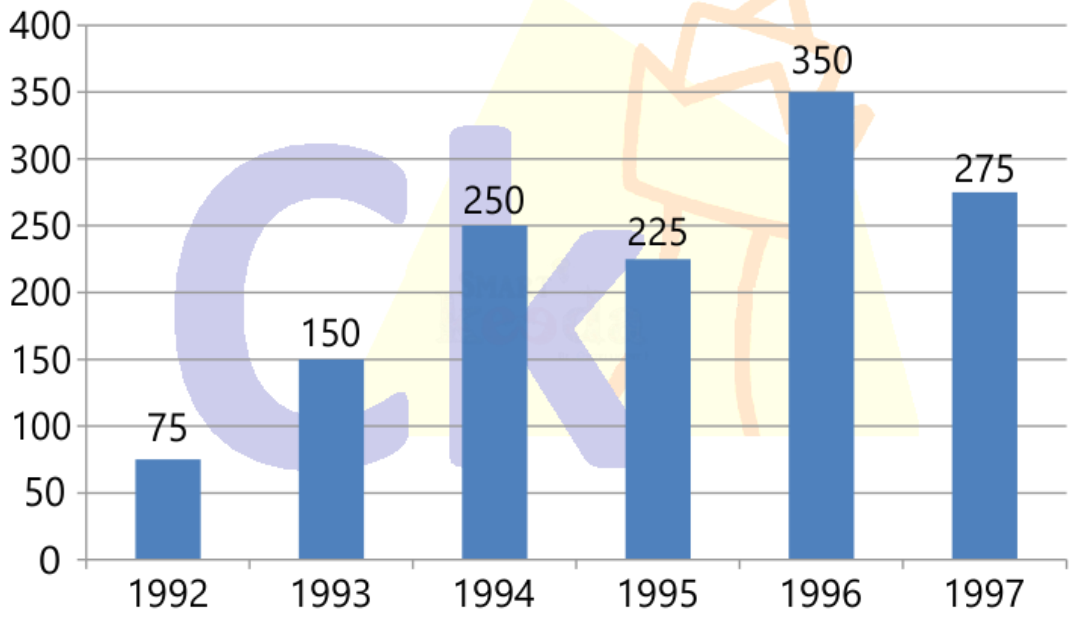

Export

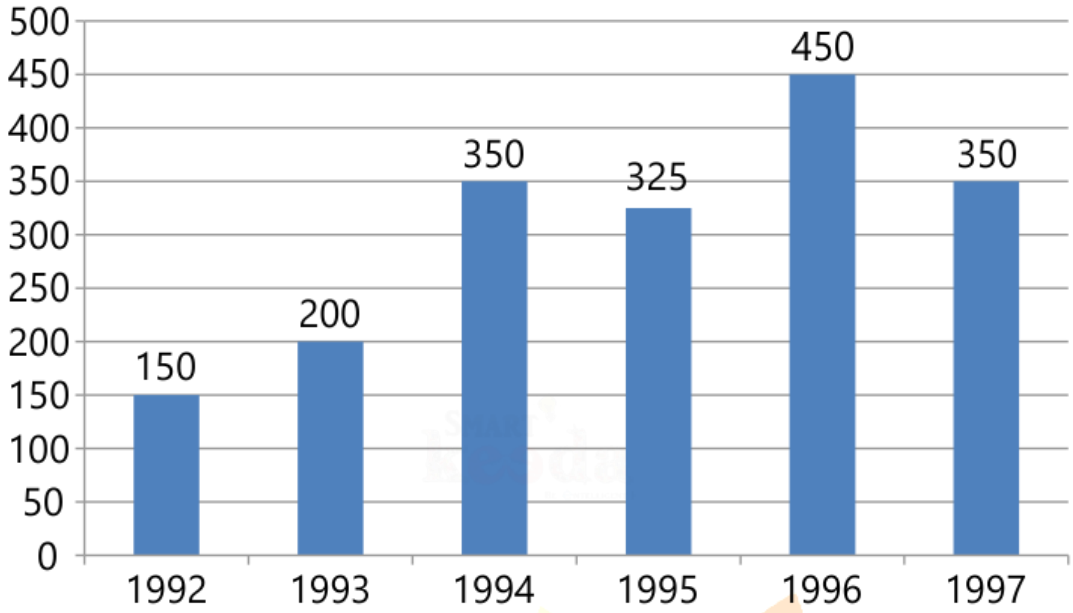

Q166) The value of exports in 1996 was what percent of the average value of imports in the year 1994, 1995 and 1997?
A.200
B.100
C.300
D.150
E. None of these

Q167) The value of exports in 1994 was exactly what percent of the value of imports in the same year?
A.125
B.160
C.200
D.75
E. None of these
Q168) What was the approximate difference between the value of average exports and the value of average import of the given years?
A.Rs. 85 crores
B.Rs. 100 crores
C.Rs. 75 crores
D.Rs. 90 crores
E.Rs. 80 crores
Q169) In which of the following years was the difference between the value of exports and the value of imports exactly Rs. 100 crores?
A.1993
B.1996
C.1995

D.1997
E. More than one year
Q170) What was the percentage increase in the value of exports from 1995 to 1996?
A.150
B.100
C.75
D.50
E. None of these

Directions(171-175) : Study the following graph carefully & answer the questions given below it.

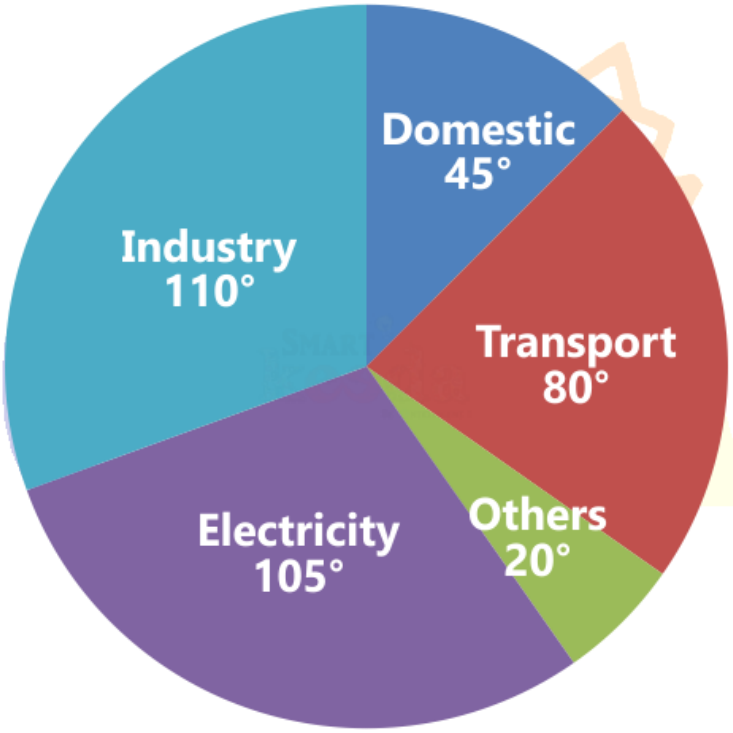

The basic fuel expenditure of a country is dominated by four major uses - Domestic, Transport, Industry and Electricity. In 1992, the total amount of energy used was equivalent to 600 million tonnes of coal.

Q171) The energy consumed for other purposes is approximately what percentage of total energy consumed for the other four major uses in 1992 was?

A.5%
B.6%
C.20%
D.33%
E. None of these

For Books Mocks or Classroom / Online Courses Contact Cetking:
Thane – 09930028086, Vashi – 09820377380, Dadar – 09167917984, Andheri – 09833579791, Borivali – 082919 84030, Pune – 09167690141, Nashik – 08796489499, Nagpur - 7045725232, Aurangabad – 08796489499.
Books and Online Programs: Books Mocks Shortcuts eClasses Workshops
Call 09594938931, 07045094141. Or Buy online directly: https://www.cetking.in/shop/

Q172) What is difference between energy used for domestic purposes and other purposes in the country in 1992?

A. 35.33 million tonnes of coal
B. 41.67 million tonnes of coal
C. 52.75 million tonnes of coal
D. Can't be determined
E. None of these

Q173) The difference between the fuel consumption of Industry and Transport in 1992 was equal to?

A. 30 million tonnes of coal
B. 45 million tonnes of coal
C. 50 million tonnes of coal
D. 57 million tonnes of coal
E. None of these

Q174) If the energy requirement of electricity in 1992 were 350 million tonnes, the amount of additional primary energy required would be?

A. 600 million tonnes of coal
B. 1200 million tonnes of coal
C. 1810 million tonnes of coal
D. 2100 million tonnes of coal
E. None of these

Q175) If instead of coal, oil has been used in industry purposes and if 1 tonne of coal is equivalent to 3/4 tonnes of oil, what approximate amount of oil will be required in industry?

A. 132.6 million tonnes
B. 134.6 million tonnes
C. 126 million tonnes
D. 122.6 million tonnes
E. None of these

Q176) Choose the alternative which is closely resembles the water-image of the given combination.

NUCLEAR

(1) 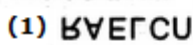
(2) 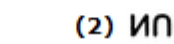
(3) 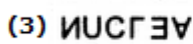
(4) 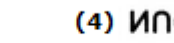

A.1 B.2 C.3 D.4 E. None of these

Q177) Choose the alternative which is closely resembles the water-image of the given combination.

bridge

(1) 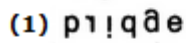
(2) 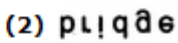
(3) 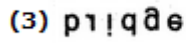
(4) 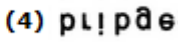

For Books Mocks or Classroom / Online Courses Contact Cetking:
Thane – 09930028086, Vashi – 09820377380, Dadar – 09167917984, Andheri – 09833579791, Borivali – 082919 84030, Pune – 09167690141, Nashik – 08796489499, Nagpur - 7045725232, Aurangabad – 08796489499.
Books and Online Programs: Books Mocks Shortcuts eClasses Workshops
Call 09594938931, 07045094141. Or Buy online directly: https://www.cetking.in/shop/

A.1 B.2 C.3 D.4 E. None of these

Q178) Choose the alternative which is closely resembles the water-image of the given combination.

GR98AP76ES

(1) GR68AP19ES (2) GR98AP19ES

(3) GR98AP19ES (4) GR98AP19ES

A.1 B.2 C.3 D.4 E. None of these

Q179) Choose the alternative which is closely resembles the water-image of the given combination.

A1M3b

(1) A1W3P (2) A1W3P

(3) A1W3P (4) A1W3P

A.1 B.2 C.3 D.4 E. None of these

Q180) Choose the alternative which is closely resembles the water-image of the given combination.

E8t4e9C

(1) E8t4e9C (2) E8t4e9C

(3) E8t4e9C (4) E8t4e9C

A.1 B.2 C.3 D.4 E. None of these

Q181) Choose the alternative which is closely resembles the mirror image of the given combination.

ANS43Q12

(1) ANS43Q12 (2) ANS43Q12

(3) ANS43Q12 (4) ANS43Q12

A.1 B.2 C.3 D.4 E. None of these

Q182) Choose the alternative which is closely resembles the mirror image of the given combination.

TARAIN1014A

(1) TARAIN1014A (2) TARAIN1014A

(3) TARAIN1014A (4) TARAIN1014A

A.1 B.2 C.3 D.4 E. None of these

Q183) Choose the alternative which is closely resembles the mirror image of the given combination.

1965 INDOPAK

(1) ꓘAꓤOꓠNI 5961 (2) ꓤAꓘI NIꓠO1 9 5 5

(3) ꓘAꓤOꓠNI 1 9 5 5 (4) ꓘAꓤOꓠNI 5 9 6 1

A.1 B.2 C.3 D.4 E. None of these

Q184) Choose the alternative which is closely resembles the mirror image of the given combination.

MALAYALAM

(1) MALAYALAM (2) MAꓠAYAꓠAM

(3) WAꓠAYAꓠAW (4) MAꓤAYAꓤAM

A.1 B.2 C.3 D.4 E. None of these

Q185) Choose the alternative which is closely resembles the mirror image of the given combination.

EFFECTIVE

(1) ƎVITƆƎFFƎ (2) EVITCEFFE

(3) ƎFFƎƆTIVƎ (4) ƎVITƆƎFƎ

A.1 B.2 C.3 D.4 E. None of these

Q186)

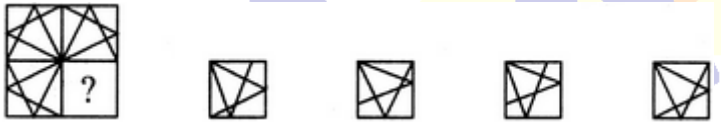

Identify the figure that completes the pattern.

(X) (1) (2) (3) (4)

A.1 B.2 C.3 D.4 E. None of these

Q187)

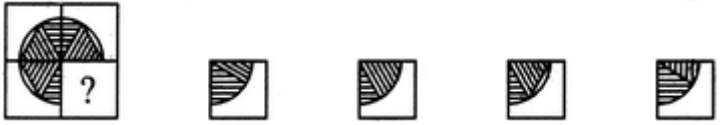

Identify the figure that completes the pattern.

(X) (1) (2) (3) (4)

A.1 B.2 C.3 D.4 E. None of these

Q188) Identify the figure that completes the pattern.

For Books Mocks or Classroom / Online Courses Contact Cetking:
Thane – 09930028086, Vashi – 09820377380, Dadar – 09167917984, Andheri – 09833579791, Borivali – 082919 84030, Pune – 09167690141, Nashik – 08796489499, Nagpur - 7045725232, Aurangabad – 08796489499.
Books and Online Programs: Books Mocks Shortcuts eClasses Workshops
Call 09594938931, 07045094141. Or Buy online directly: https://www.cetking.in/shop/

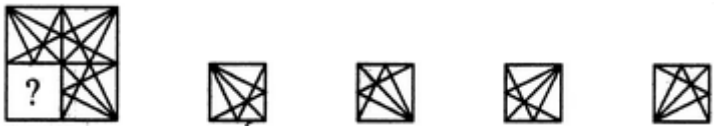

(X) (1) (2) (3) (4)

A.1 B.2 C.3 D.4 E. None of these

Q189)

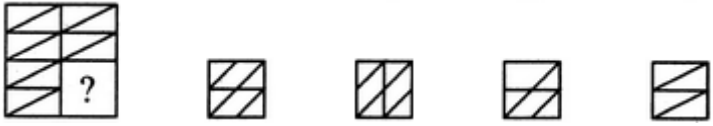

Identify the figure that completes the pattern.

(X) (1) (2) (3) (4)

A.1
B.2
C.3
D.4
E. None of these

Q190)

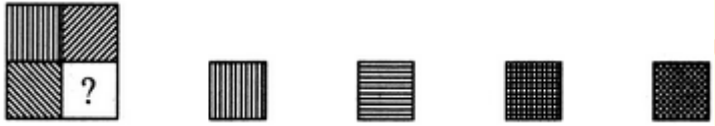

Identify the figure that completes the pattern.

(X) (1) (2) (3) (4)

A.1
B.2
C.3
D.4
E. None of these

Q191)

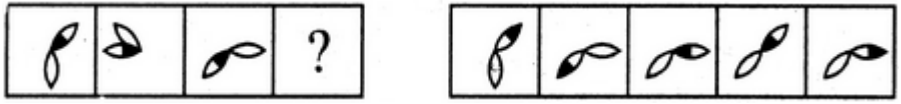

Select a suitable figure from the Answer Figures that would replace the question mark (?).

Problem Figures: Answer Figures:

(A) (B) (C) (D) (1) (2) (3) (4) (5)

A.1
B.2
C.3
D.4
E.5

Q192)

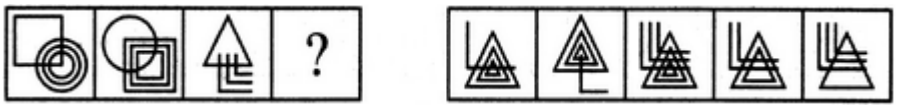

Select a suitable figure from the Answer Figures that would replace the question mark (?).

Problem Figures: Answer Figures:

For Books Mocks or Classroom / Online Courses Contact Cetking:
Thane – 09930028086, Vashi – 09820377380, Dadar – 09167917984, Andheri – 09833579791, Borivali – 082919 84030, Pune – 09167690141, Nashik – 08796489499, Nagpur - 7045725232, Aurangabad – 08796489499.
Books and Online Programs: Books Mocks Shortcuts eClasses Workshops
Call 09594938931, 07045094141. Or Buy online directly: https://www.cetking.in/shop/

(A) (B) (C) (D) (1) (2) (3) (4) (5)

A.1
B.2
C.3
D.4
E.5

Q193)

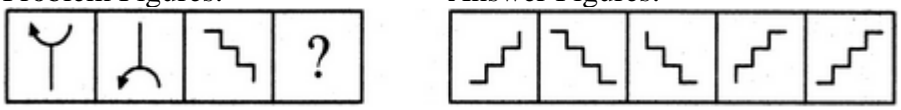

Select a suitable figure from the Answer Figures that would replace the question mark (?).

Problem Figures: Answer Figures:

(A) (B) (C) (D) (1) (2) (3) (4) (5)

A.1
B.2
C.3
D.4
E.5

Q194)

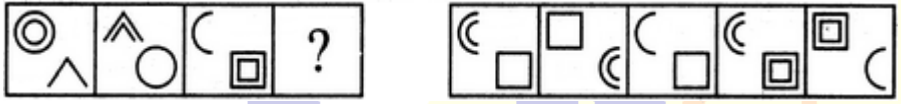

Select a suitable figure from the Answer Figures that would replace the question mark (?).

Problem Figures: Answer Figures:

(A) (B) (C) (D) (1) (2) (3) (4) (5)

A.1
B.2
C.3
D.4
E.5

Q195)

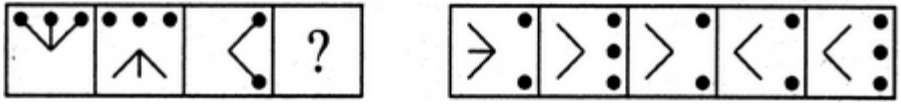

Select a suitable figure from the Answer Figures that would replace the question mark (?).

Problem Figures: Answer Figures:

(A) (B) (C) (D) (1) (2) (3) (4) (5)

A.1
B.2
C.3
D.4
E.5

For Books Mocks or Classroom / Online Courses Contact Cetking:
Thane – 09930028086, Vashi – 09820377380, Dadar – 09167917984, Andheri – 09833579791, Borivali – 082919 84030, Pune – 09167690141, Nashik – 08796489499, Nagpur - 7045725232, Aurangabad – 08796489499.
Books and Online Programs: Books Mocks Shortcuts eClasses Workshops
Call 09594938931, 07045094141. Or Buy online directly: https://www.cetking.in/shop/

Q196)

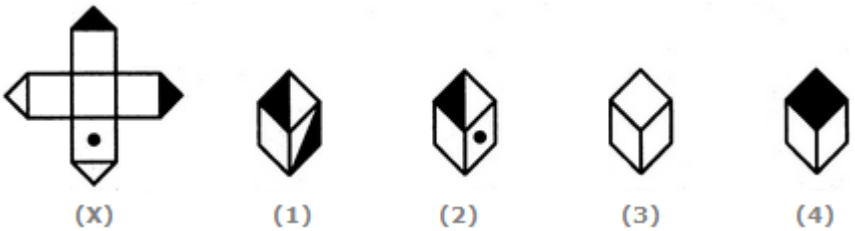

Choose the box that is similar to the box formed from the given sheet of paper (X).

A.1 and 2 only
B.2 and 4 only
C.2 and 3 only
D.1 and 4 only

Q197)

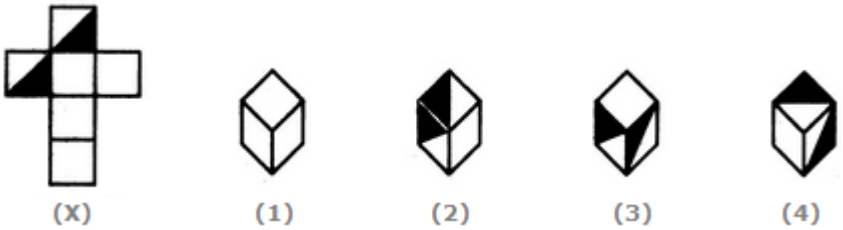

Choose the box that is similar to the box formed from the given sheet of paper (X).

A.1 and 4 only
B.3 and 4 only
C.1 and 2 only
D.2 and 3 only

Q198)

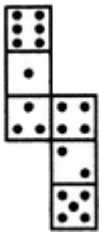

How many dots lie opposite to the face having three dots, when the given figure is folded to form a cube?

A.2
B.4
C.5
D.6

Q199)

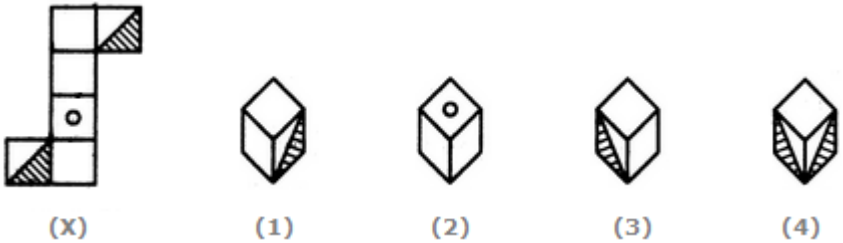

Choose the box that is similar to the box formed from the given sheet of paper (X).

A.1 and 3 only

For Books Mocks or Classroom / Online Courses Contact Cetking:
Thane – 09930028086, Vashi – 09820377380, Dadar – 09167917984, Andheri – 09833579791, Borivali – 082919 84030, Pune – 09167690141, Nashik – 08796489499, Nagpur - 7045725232, Aurangabad – 08796489499.
Books and Online Programs: Books Mocks Shortcuts eClasses Workshops
Call 09594938931, 07045094141. Or Buy online directly: https://www.cetking.in/shop/

B.1 and 4 only
C.2 and 4 only
D.3 and 4 only

Q200)

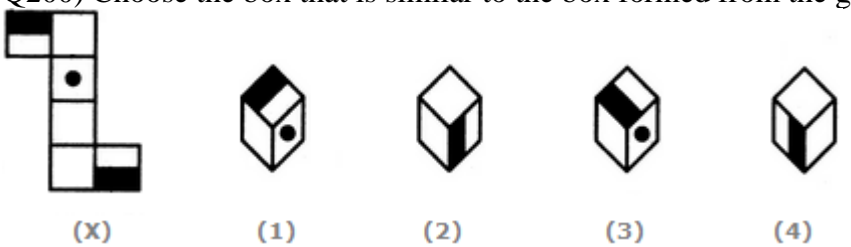

Choose the box that is similar to the box formed from the given sheet of paper (X).

A.1 and 2 only
B.2 and 3 only
C.2 and 4 only
D.1, 2, 3 and 4

ANSWERS:

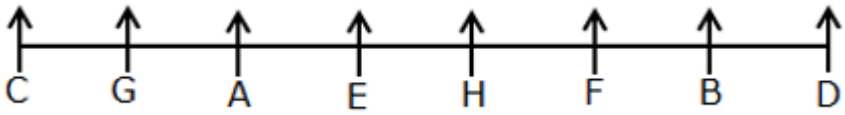

Directions (1-5) :

We have,

- G sits second from one of the ends.
- Only three persons sit between G and F, who sits second to the left of D.

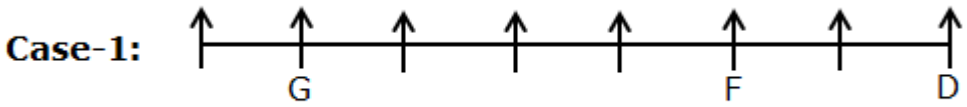

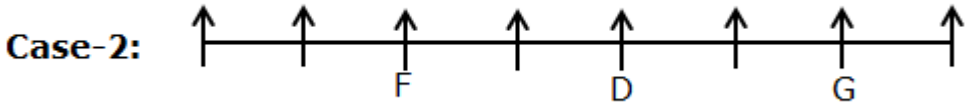

From the above condition, there are two possibilities

Again, we have,

- E sits third to the left of B and sits immediate left of H.
- The number of persons sitting between H and G is the same as the number of persons sitting between E and C.
- A doesn't sit at any extreme ends.

So, Case-2 gets eliminated, hence Case-1 shows the final arrangement

For Books Mocks or Classroom / Online Courses Contact Cetking:
Thane – 09930028086, Vashi – 09820377380, Dadar – 09167917984, Andheri – 09833579791, Borivali – 082919 84030, Pune – 09167690141, Nashik – 08796489499, Nagpur - 7045725232, Aurangabad – 08796489499.
Books and Online Programs: Books Mocks Shortcuts eClasses Workshops
Call 09594938931, 07045094141. Or Buy online directly: https://www.cetking.in/shop/

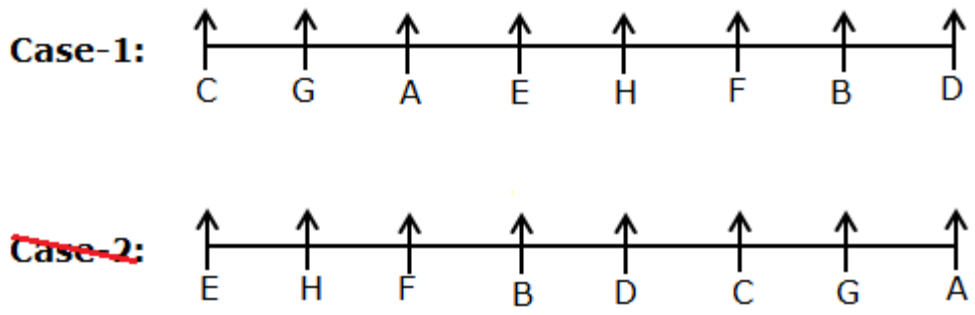

Q1) Answer: C
Q2) Answer: E
Q3) Answer: C (Only B, E and G)
Q4) Answer: A
Q5) Answer: D (The first person sits to the left of the second person with equal persons in between except option d)]

Q6) ANS : D

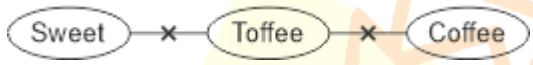

Venn Diagram Method:

Analytical Method:

E + E = No conclusion

Thus, neither conclusion I nor conclusion II follows.

Hence, option D is correct.

Q7) ANS : B

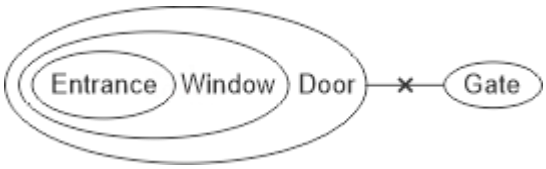

Venn Diagram Method:

Analytical Method:

All entrances are windows (A) + All windows are doors (A) + [No gate is a door (E)] = No door is a gate (E) = A + E = E = No entrance is a gate.

Hence, conclusion II follows .

Again,

All window are doors (A) + [No gate is a door (E)] = No door is a gate (E) = A + E = E = No window is a gate.

For Books Mocks or Classroom / Online Courses Contact Cetking:
Thane – 09930028086, Vashi – 09820377380, Dadar – 09167917984, Andheri – 09833579791, Borivali – 082919 84030, Pune – 09167690141, Nashik – 08796489499, Nagpur - 7045725232, Aurangabad – 08796489499.
Books and Online Programs: Books Mocks Shortcuts eClasses Workshops
Call 09594938931, 07045094141. Or Buy online directly: https://www.cetking.in/shop/

Thus, conclusion I does not follow.

Hence, option B is correct.

Q8)

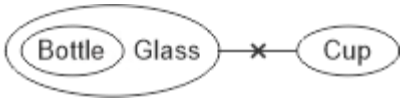

Venn Diagram Method:

Analytical Method:

All bottles are glasses (A) + [No cup is a glass (E)] = No glass is a cup (E) = A + E = E = No bottle is a cup.

Hence, conclusion I follows.

Again,

All bottles are glasses (A) = Some glasses are bottles (I). It means,

At least some glasses are bottles.

Hence conclusion II follows.

Thus, both conclusion I and II follow.

Hence, option E is correct.

Q9) ANS : E
Checking C1: At least some jackets are frocks.

Using S3 and S2,

Some jackets are pants + No pants are frocks = Some jackets are not frocks. Hence, C1 doesn't follow.

Checking C2: No jacket is a frock.

Clearly, we can observe that we have already got a definite conclusion above between the classes 'jacket' and 'frock'. Hence, C2 doesn't follow either.

However, we closely observe, we can find that both C1 and C2 together form a complementary pair and therefore either C1 or C2 definitely follows.

Option E is hence the correct answer.

For Books Mocks or Classroom / Online Courses Contact Cetking:
Thane – 09930028086, Vashi – 09820377380, Dadar – 09167917984, Andheri – 09833579791, Borivali – 082919 84030, Pune – 09167690141, Nashik – 08796489499, Nagpur - 7045725232, Aurangabad – 08796489499.
Books and Online Programs: Books Mocks Shortcuts eClasses Workshops
Call 09594938931, 07045094141. Or Buy online directly: https://www.cetking.in/shop/

Q10) ANS : B
Checking Conclusion I: Some bottles are not pans.

Here, neither S1 nor S2 is a negative statement, a negative conclusion between the classes of 'Bottles' and 'Pans' is not possible. C1, hence, doesn't follow.

Checking Conclusion II: Some mugs may not be jugs.

In S3 it's given that 'Some jugs are not mugs'. Here, we are not sure of the elements of the class 'Mugs'. Clearly, we can say that 'Some mugs may not be jugs'. C2, hence, follows.

Option B is hence the correct answer.

Q11) Option A
Rabies is caused by **Dog Malaria** is caused by **Mosquito**.

Q12) Option A
Detailed description of a man's life is **Biography.**
Similarly, detailed description of a Nations is called **History.**
Q13) Option D
Q14) ANS C
As Water of a River flows similarly water of Pool is Stagnant.
Q15) ANS D
As cat has Paw similarly Horse has Hoof.
Q16) Correct Option: B

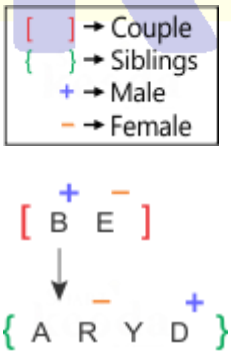

Decoded representation:

B is the father of A. R is the sister of A. R is the daughter of E. E is the mother of Y. D is the brother of Y.

Thus clearly, only option B i.e. R is the sisiter of Y

Q17) Correct Option: C

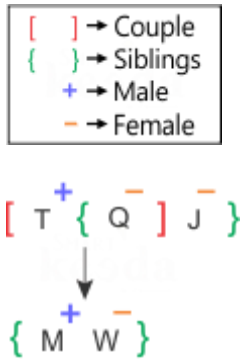

Decoded representation:

M is the son of T. T is the father of W. W is the daughter of Q. J is the sister of Q.

For Books Mocks or Classroom / Online Courses Contact Cetking:
Thane – 09930028086, Vashi – 09820377380, Dadar – 09167917984, Andheri – 09833579791, Borivali – 082919 84030, Pune – 09167690141, Nashik – 08796489499, Nagpur - 7045725232, Aurangabad – 08796489499.
Books and Online Programs: Books Mocks Shortcuts eClasses Workshops
Call 09594938931, 07045094141. Or Buy online directly: https://www.cetking.in/shop/

J is the maternal aunt of M.

Hence option C is correct.

Q18) Correct Option: D

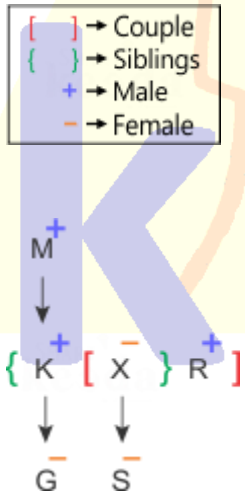

Decoded representation:

G is the daughter of K. K is the son of M. M is the father of X. X is the mother of S. S is the daughter of R.

Except, "K is the paternal uncle of S." all other conclusions can be derived.

Hence option D is correct.

Q19) Correct Option: E

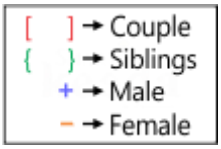

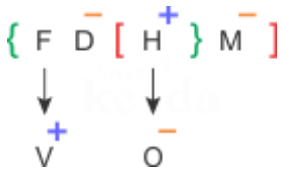

Decoded representation:

V is the son of F. D is the sister of F. H is the brother of D. H is the father of O. O is the daughter of M.

As we don't know whether F is the father or mother of V, thus we can't determine whether M is the Maternal aunt or Paternal aunt of V.

Hence, option E is correct.

Q20)

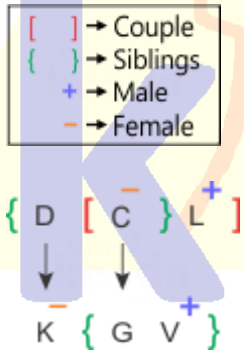

Correct Option: A
Decoded Representation:

K is the daughter of D. C is the sister of D. C is the mother of G. V is the brother of G. V is the son of L.

L is the husband of C.

Hence option A is correct.

Q21) Option C
P - M → P is the brother of M
M + N → M is the mother of N
N x Q → N is the sister of Q
Therefore, P is the maternal uncle of Q.
Q22) Option A
The father of the boy's uncle → the grandfather of the boy and daughter of the grandfather → sister of father.

Q23) Option : D

For Books Mocks or Classroom / Online Courses Contact Cetking:
Thane – 09930028086, Vashi – 09820377380, Dadar – 09167917984, Andheri – 09833579791, Borivali – 082919 84030, Pune – 09167690141, Nashik – 08796489499, Nagpur - 7045725232, Aurangabad – 08796489499.
Books and Online Programs: Books Mocks Shortcuts eClasses Workshops
Call 09594938931, 07045094141. Or Buy online directly: https://www.cetking.in/shop/

Explanation:
If D is Male, the answer is Nephew.
If D is Female, the answer is Niece.
As the sex of D is not known, hence, the relation between D and A cannot be determined.
Note: Niece - A daughter of one's brother or sister, or of one's brother-in-law or sister-in-law.
Nephew - A son of one's brother or sister, or of one's brother-in-law or sister-in-law.

Q24) Option : D
Explanation:
M x N → M is the father of N
N - C → N is the sister of C
and C + F → C is the brother of F.
Hence, M is the father of C or C is the son of M.

Q25) Option : C
Explanation:
On 31st December, 2005 it was Saturday.
Number of odd days from the year 2006 to the year 2009 = (1 + 1 + 2 + 1) = 5 days.
∴ On 31st December 2009, it was Thursday.
Thus, on 1st Jan, 2010 it is Friday.

Q26) correct option : C
The hands of a clock coincide 11 times in every 12 hours, since between 11 and 1, they coincide only once, i.e., at 12 o'clock (12:00, 1:05, 2:11, 3:16, 4:22, 5:27, 6:32, 7:38, 8:44, 9:49, 10:55).
Q27) Option D
Explanation:
R is in every group of letter and 4 is in every group of numbers so R = 4 C L E A R = 5 6 7 8 4 , S P A R E = 9 0 8 4 7 Here 847 are common So CL = 56 and SP = 90 Thus C A R E = 8 4 7
Q28) Option B
Explanation:
C AL AN DE R = C IR CU LA R
C LA NA ED R = C RI UC AL R
Here first and last letters are not
dispositioned but other pairs are being reversed
Q29) Option A
Explanation:
There are two groups LIG and HT each being reversed
LIG HT RAI, NY
GIL TH IAR, YN

Q30) **Option:** A
Explanation :
Add two in the serial number of letters as :
D = 4th + 2 = 6
R= 18th + 2 = 20
L = 12th + 2 = 14

A = Ist + 2 = 3
L = 12th + 2 = 14

Q31) **Option:** A
Explanation :
3+1=4 of the code
5-1=4 of the code
7+1=8 of the code
9-1=8 of the code
6+1=7 of the code

as	3	5	7	9	6
	+1	-1	+1	-1	+1
	4	4	8	8	7

So	4	6	8	2	3
	+1	-1	+1	-1	+1
	5	5	9	1	4

Q32) OPTION- A
Solution: By arranging the words in the alphabetical order, we have: Elect, Elector, Electric, Electrode, and Electron. Hence, Electric will come in the middle.

Q33) OPTION- D
Solution: By arranging the words in the alphabetical order, we have: Backing, Banishing, Banking, Barricading, and Bathing. Hence, Banishing will come at the second place.

Q34) OPTION- D
Solution: Alphabetical order is: Crude, Cruise, Crumb, Crupper, and Crusade. So, 'Crumb' will come in the middle.

Q35) OPTION- D
Solution: Alphabetical order is: Miniature, Minimalist, Ministerial, Manipulate, and Minority. So, 'Ministerial' will come in middle.

Q36) OPTION- B
Solution: Alphabetical order is: Sentence, Sententious, Sentimentally, Sentimentalize, and Sentinel. So, 'Sentimentally' will come in Middle.

Q37)

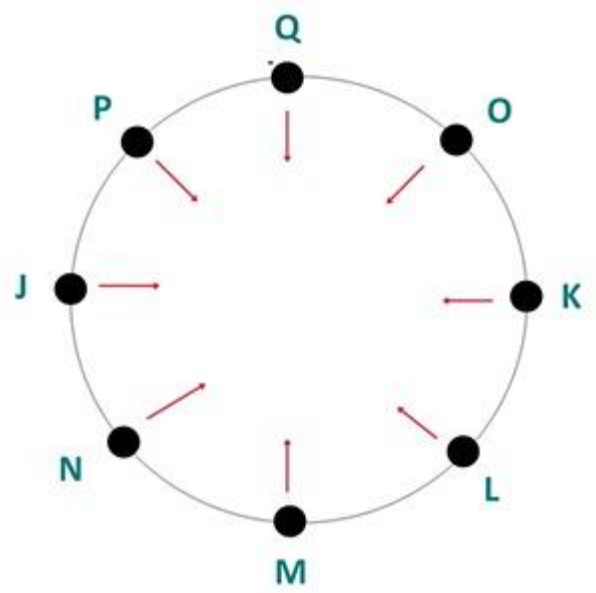

Correct Option: B
Kindly refer to the video for complete seating arrangement.

For Books Mocks or Classroom / Online Courses Contact Cetking:
Thane – 09930028086, Vashi – 09820377380, Dadar – 09167917984, Andheri – 09833579791, Borivali – 082919 84030, Pune – 09167690141, Nashik – 08796489499, Nagpur - 7045725232, Aurangabad – 08796489499.
Books and Online Programs: Books Mocks Shortcuts eClasses Workshops
Call 09594938931, 07045094141. Or Buy online directly: https://www.cetking.in/shop/

As you can see from the final diagram that N is an immediate neighbour of J. The option 'B' hence is correct.

Q38)

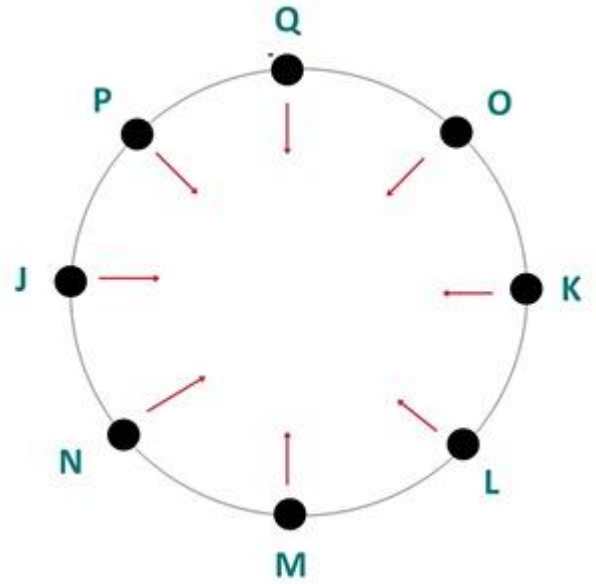

Correct Option: B
Kindly refer to the video for complete seating arrangement.

As you can see from the final diagram that N is an immediate neighbour of J. The option 'B' hence is correct.

Q39)

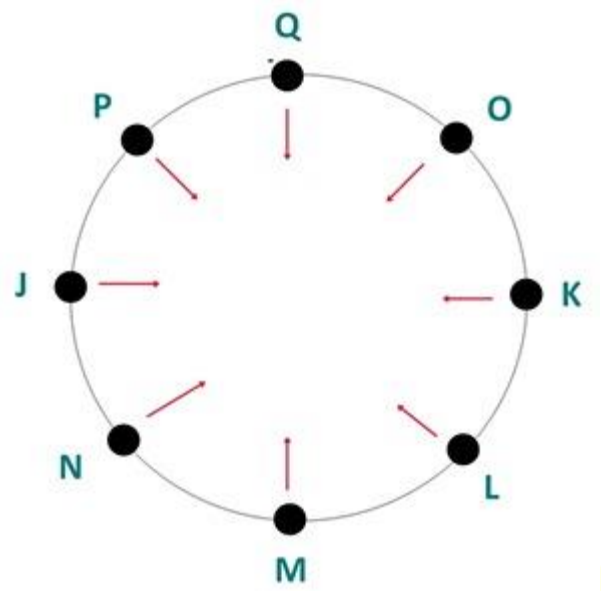

Correct Option: E

Kindly refer to the video for complete seating arrangement given in the explanation part of the Q. No. 1.

From the final diagram give above, one can clearly infer that in every given option except 'E', 2nd person is sitting immideate left to the 1st person. Therefore, option 'E' is odd one out here.

Q40)

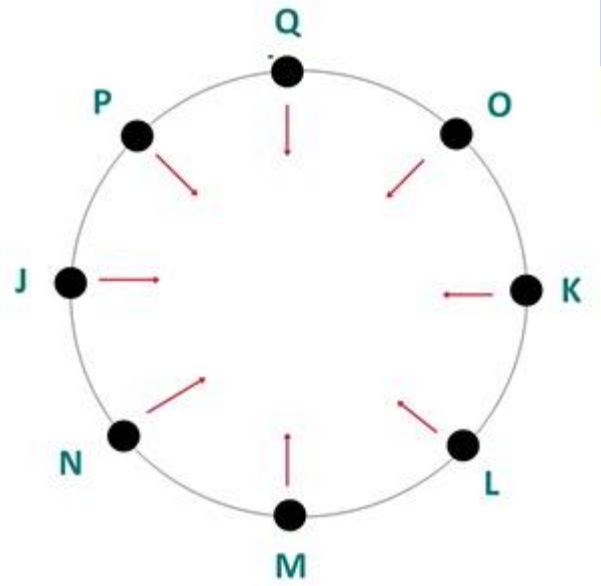

Correct Option: C
Kindly refer to the video for complete seating arrangement given in the explanation part of the Q. No. 1.

From the final diagram given above, one can clearly see that N is sitting 3rd to the left of K.

Q41)

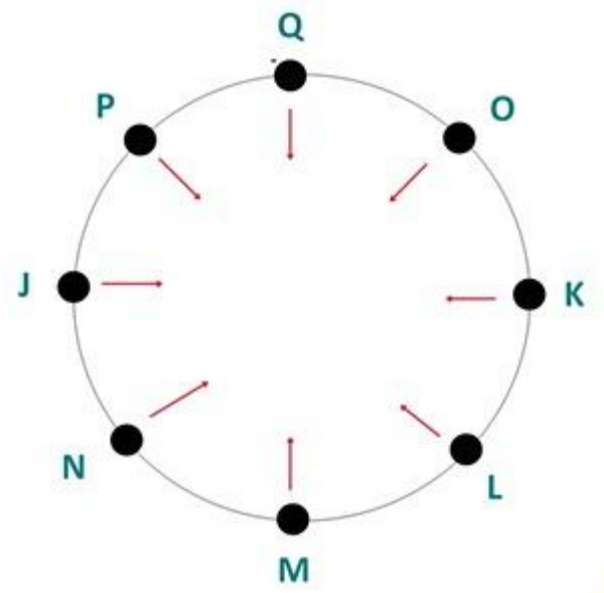

Correct Option: B

For Books Mocks or Classroom / Online Courses Contact Cetking:
Thane – 09930028086, Vashi – 09820377380, Dadar – 09167917984, Andheri – 09833579791, Borivali – 082919 84030, Pune – 09167690141, Nashik – 08796489499, Nagpur - 7045725232, Aurangabad – 08796489499.
Books and Online Programs: Books Mocks Shortcuts eClasses Workshops
Call 09594938931, 07045094141. Or Buy online directly: https://www.cetking.in/shop/

Kindly refer to the video for complete seating arrangement given in the explanation part of the Q. No. 1.

From the final diagram given above, it's evident that counting from the right of K there are only two persons O and Q sitting between K and P. The answer, hence, is option 'B'.

Q42) Correct Option: D
Dimple is sitting between Fatima and Gagan.

Option D, is hence the correct answer.

Common explanation:

Reference:

Fatima is fourth to the right of Chaya and second to the left of Kaushal, who is fifth to the right of Ajit.
Gagan is second to the right of Chaya.
Beena is fourth to the left of Gagan.

Inference:

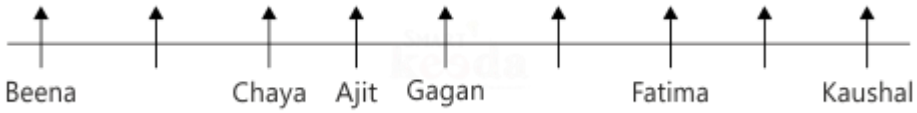

Reference:

There are only three persons between Jaya and Ajit.

For Books Mocks or Classroom / Online Courses Contact Cetking:
Thane – 09930028086, Vashi – 09820377380, Dadar – 09167917984, Andheri – 09833579791, Borivali – 082919 84030, Pune – 09167690141, Nashik – 08796489499, Nagpur - 7045725232, Aurangabad – 08796489499.
Books and Online Programs: Books Mocks Shortcuts eClasses Workshops
Call 09594938931, 07045094141. Or Buy online directly: https://www.cetking.in/shop/

Inference:

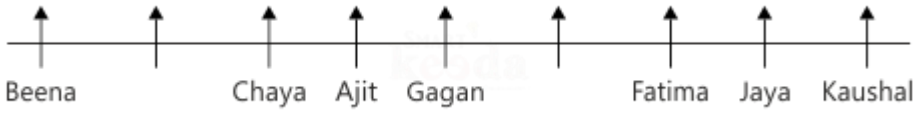

Reference:

Dimple is not an immediate neighbour of either Kaushal or Beena.

Inference:

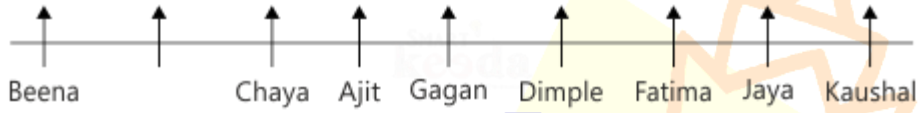

Final image:

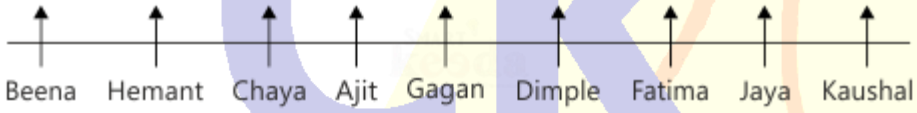

Q43) Correct Option: A
Gagan is third to the right of Hemant.

Option A, is hence the correct answer.

Common explanation:

Reference:

Fatima is fourth to the right of Chaya and second to the left of Kaushal, who is fifth to the right of Ajit.
Gagan is second to the right of Chaya.
Beena is fourth to the left of Gagan.

Inference:

For Books Mocks or Classroom / Online Courses Contact Cetking:
Thane – 09930028086, Vashi – 09820377380, Dadar – 09167917984, Andheri – 09833579791, Borivali – 082919 84030, Pune – 09167690141, Nashik – 08796489499, Nagpur - 7045725232, Aurangabad – 08796489499.
Books and Online Programs: Books Mocks Shortcuts eClasses Workshops
Call 09594938931, 07045094141. Or Buy online directly: https://www.cetking.in/shop/

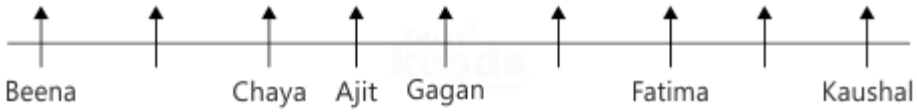

Reference:

There are only three persons between Jaya and Ajit.

Inference:

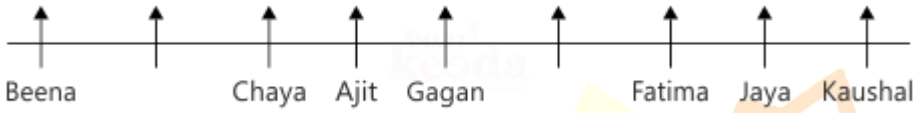

Reference:

Dimple is not an immediate neighbour of either Kaushal or Beena.

Inference:

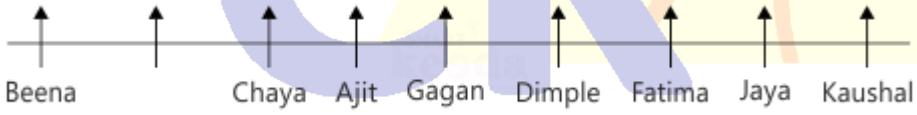

Final image:

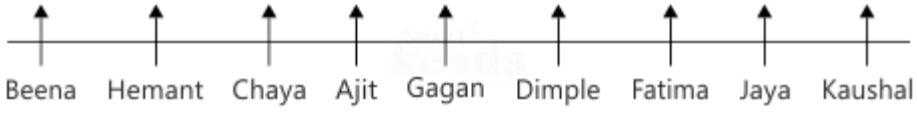

Q44) Correct Option: B
Gagan is third to the left of Jaya.

Option B, is hence the correct answer.

Common explanation:

For Books Mocks or Classroom / Online Courses Contact Cetking:
Thane – 09930028086, Vashi – 09820377380, Dadar – 09167917984, Andheri – 09833579791, Borivali – 082919 84030, Pune – 09167690141, Nashik – 08796489499, Nagpur - 7045725232, Aurangabad – 08796489499.
Books and Online Programs: Books Mocks Shortcuts eClasses Workshops
Call 09594938931, 07045094141. Or Buy online directly: https://www.cetking.in/shop/

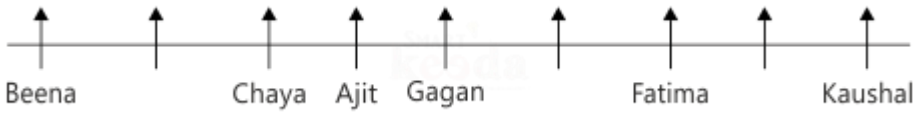

Reference:

Fatima is fourth to the right of Chaya and second to the left of Kaushal, who is fifth to the right of Ajit.
Gagan is second to the right of Chaya.
Beena is fourth to the left of Gagan.

Inference:

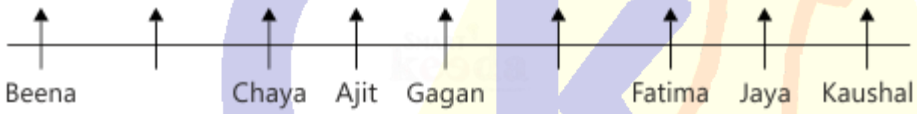

Reference:

There are only three persons between Jaya and Ajit.

Inference:

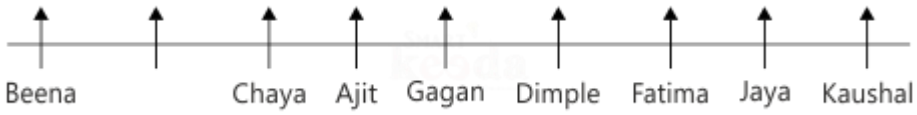

Reference:

Dimple is not an immediate neighbour of either Kaushal or Beena.

Inference:

Final image:

For Books Mocks or Classroom / Online Courses Contact Cetking:
Thane – 09930028086, Vashi – 09820377380, Dadar – 09167917984, Andheri – 09833579791, Borivali – 082919 84030, Pune – 09167690141, Nashik – 08796489499, Nagpur - 7045725232, Aurangabad – 08796489499.
Books and Online Programs: Books Mocks Shortcuts eClasses Workshops
Call 09594938931, 07045094141. Or Buy online directly: https://www.cetking.in/shop/

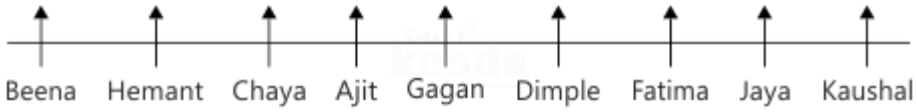

Q45) Correct Option: C
Kaushal and Beena are sitting at the extreme ends of line.

Option C, is hence the correct answer.

Common explanation:

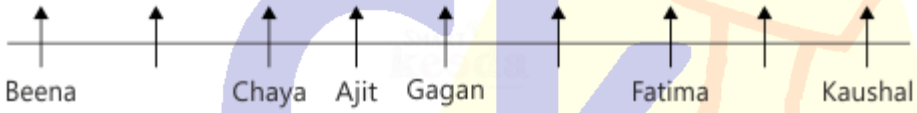

Reference:

Fatima is fourth to the right of Chaya and second to the left of Kaushal, who is fifth to the right of Ajit.
Gagan is second to the right of Chaya.
Beena is fourth to the left of Gagan.

Inference:

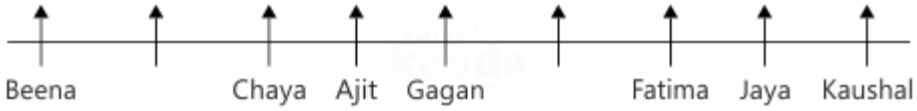

Reference:

There are only three persons between Jaya and Ajit.

Inference:

Reference:

Dimple is not an immediate neighbour of either Kaushal or Beena.

Inference:

For Books Mocks or Classroom / Online Courses Contact Cetking:
Thane – 09930028086, Vashi – 09820377380, Dadar – 09167917984, Andheri – 09833579791, Borivali – 082919 84030, Pune – 09167690141, Nashik – 08796489499, Nagpur - 7045725232, Aurangabad – 08796489499.
Books and Online Programs: Books Mocks Shortcuts eClasses Workshops
Call 09594938931, 07045094141. Or Buy online directly: https://www.cetking.in/shop/

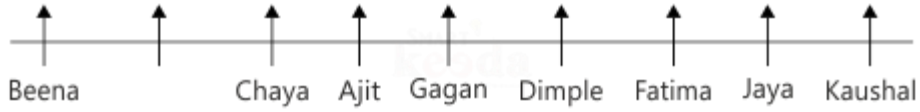

Final image:

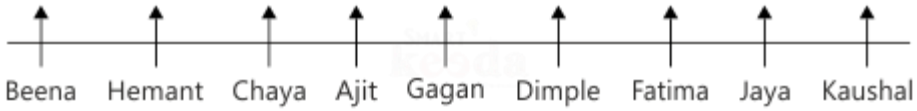

Q46) Correct Option: A

If Kaushal and Hemant exchange their places, then Chaya will be sitting on the immediate right of Kaushal.

Option A, is hence the correct answer.

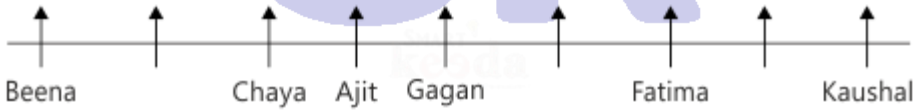

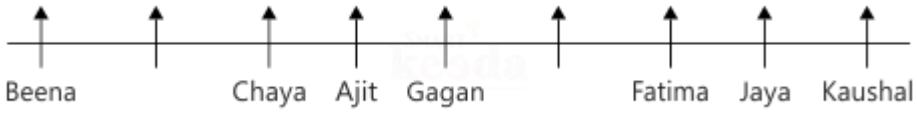

Common explanation:

Reference:

Fatima is fourth to the right of Chaya and second to the left of Kaushal, who is fifth to the right of Ajit.
Gagan is second to the right of Chaya.
Beena is fourth to the left of Gagan.

Inference:

Reference:

There are only three persons between Jaya and Ajit.

Inference:

For Books Mocks or Classroom / Online Courses Contact Cetking:
Thane – 09930028086, Vashi – 09820377380, Dadar – 09167917984, Andheri – 09833579791, Borivali – 082919 84030, Pune – 09167690141, Nashik – 08796489499, Nagpur - 7045725232, Aurangabad – 08796489499.
Books and Online Programs: Books Mocks Shortcuts eClasses Workshops
Call 09594938931, 07045094141. Or Buy online directly: https://www.cetking.in/shop/

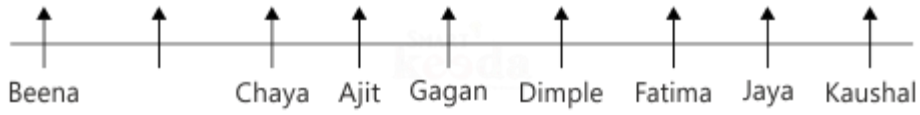

Reference:

Dimple is not an immediate neighbour of either Kaushal or Beena.

Inference:

Final image:

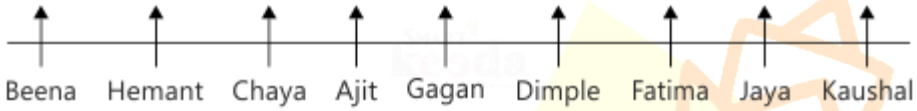

Q47) Correct Answer : C
Q48) Correct Answer : B
Explanation :
Explanation:
A unique pattern has been made into use in this series.
All numbers are (n^3 + n^2) where n is 1, 2, 3 and so on.
Q49) Correct Answer : A
Explanation :
Explanation:
6 = 1^1 + 2^1 + 3^1
14 = 1^2 + 2^2 + 3^2
36 = 1^3 + 2^3 + 3^3
98 = 1^4 + 2^4 + 3^4
Thus the next number will be
1^5 + 2^5 + 3^5 = 276
Q50) Correct Answer : C
Explanation :
Explanation:
+11 =16
+33 =49
+55 =104
+77 =181
Q51) Correct Answer : B
Explanation :

For Books Mocks or Classroom / Online Courses Contact Cetking:
Thane – 09930028086, Vashi – 09820377380, Dadar – 09167917984, Andheri – 09833579791, Borivali – 082919 84030, Pune – 09167690141, Nashik – 08796489499, Nagpur - 7045725232, Aurangabad – 08796489499.
Books and Online Programs: Books Mocks Shortcuts eClasses Workshops
Call 09594938931, 07045094141. Or Buy online directly: https://www.cetking.in/shop/

Explanation:
There are two series (8, 11, 14, 17, 20) and (7, 12, 17, 22) increasing by 3 and 5 respectively.
Q52) Correct Answer : D
Explanation :
The pattern is 1 x 2, 2 x 3, 3 x 4, 4 x 5, 5 x 6, 6 x 7, 7 x 8.
So, the next number is 8 x 9 = 72.
Q53) Correct Answer : B
Explanation :
Explanation:
Each number is the proceeding number multiplied by -2.
So, the required number is -128.
Q54) Correct Answer : B
Explanation :
Explanation:
Numbers are (23 – 1), (33 – 1), (43 – 1), (53 – 1), (63 – 1), (73 – 1) etc.
So, the next number is (83 – 1) = (512 – 1) = 511.
Q55) Correct Answer : C
Explanation :
The pattern is + 5, + 7, + 9, + 11,...
.'. Missing number = 33 + 13 = 46
Q56) Correct Answer : C
Q57) Option : C
Explanation:
There are two alphabetical series here. The first series is with the first letters only: STUVW. The second series involves the remaining letters: CD, EF, GH, IJ, KL.

Q58) Option : A
Explanation:
The middle letters are static, so concentrate on the first and third letters. The series involves an alphabetical order with a reversal of the letters. The first letters are in alphabetical order: F, G, H, I , J. The second and fourth segments are reversals of the first and third segments. The missing segment begins with a new letter.

Q59)

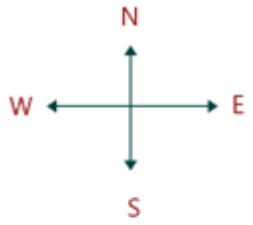

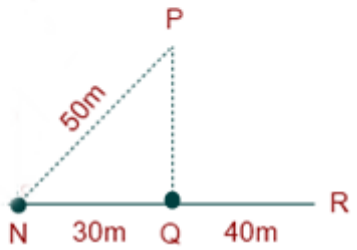

Correct Option: A

For Books Mocks or Classroom / Online Courses Contact Cetking:
Thane – 09930028086, Vashi – 09820377380, Dadar – 09167917984, Andheri – 09833579791, Borivali – 082919 84030, Pune – 09167690141, Nashik – 08796489499, Nagpur - 7045725232, Aurangabad – 08796489499.
Books and Online Programs: Books Mocks Shortcuts eClasses Workshops
Call 09594938931, 07045094141. Or Buy online directly: https://www.cetking.in/shop/

From Formula

$NP^2 = NQ^2 + PQ^2$

$\therefore \quad NP = \quad NP^2 - NQ^2$

$= \quad (50)^2 - (30)^2$

$= \quad 2500 - 900$

$= \quad 1600 = 40m$

Hence, option A is correct.

Q60)

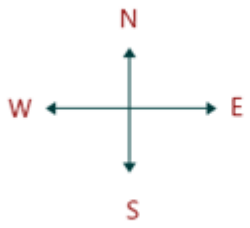

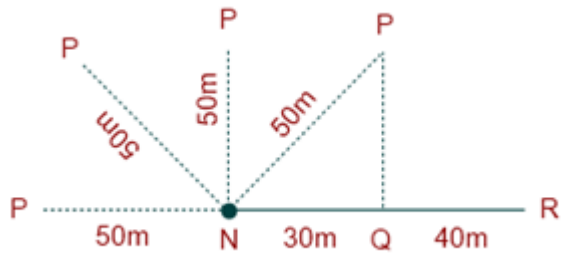

Correct Option: D

For Books Mocks or Classroom / Online Courses Contact Cetking:
Thane – 09930028086, Vashi – 09820377380, Dadar – 09167917984, Andheri – 09833579791, Borivali – 082919 84030, Pune – 09167690141, Nashik – 08796489499, Nagpur - 7045725232, Aurangabad – 08796489499.
Books and Online Programs: Books Mocks Shortcuts eClasses Workshops
Call 09594938931, 07045094141. Or Buy online directly: https://www.cetking.in/shop/

We can cleary observe from the figure that R is in either East or Southeast direction with respect to p.

Hence, option D is correct.

Q61)

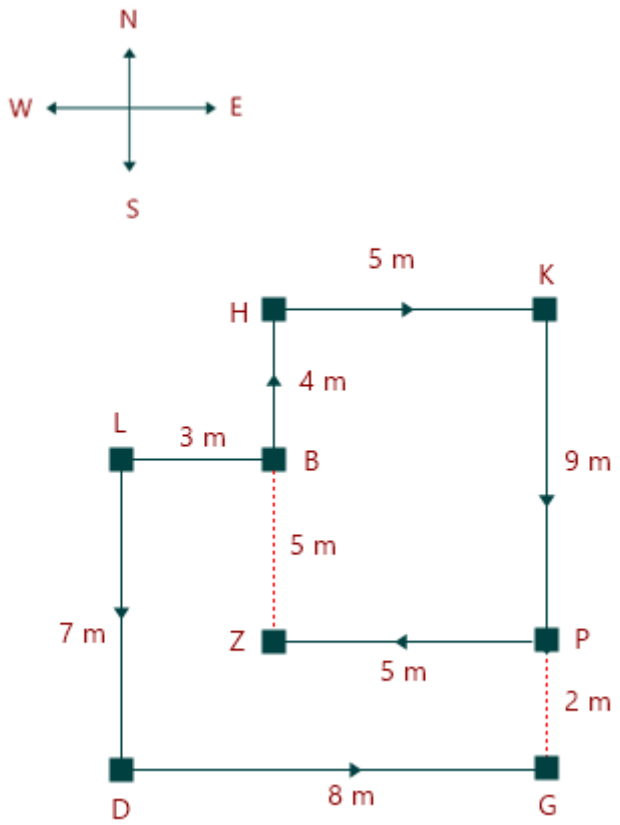

Correct Option: C

For Books Mocks or Classroom / Online Courses Contact Cetking:
Thane – 09930028086, Vashi – 09820377380, Dadar – 09167917984, Andheri – 09833579791, Borivali – 082919 84030, Pune – 09167690141, Nashik – 08796489499, Nagpur - 7045725232, Aurangabad – 08796489499.
Books and Online Programs: Books Mocks Shortcuts eClasses Workshops
Call 09594938931, 07045094141. Or Buy online directly: https://www.cetking.in/shop/

HZ = PK = 9 m

∴ BZ = HZ – BH = 9 – 4 = 5 m

Hence, option C is correct.

Q62) Correct Option: C

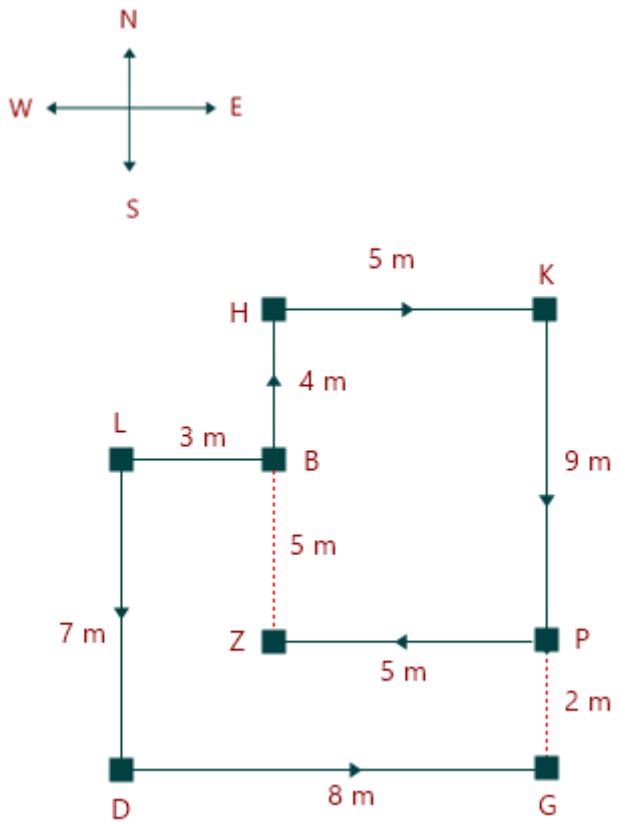

∴ KG = 4 + 7 = 11 m.

Hence, option C is correct.

Q63) Correct Option: B

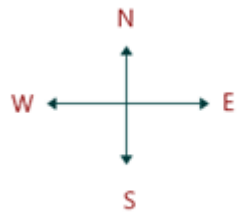

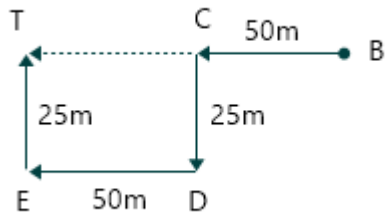

We can clearly observe from figure that the distance between starting point to end point (B to T) is 50m + 50m = 100m.

For Books Mocks or Classroom / Online Courses Contact Cetking:
Thane – 09930028086, Vashi – 09820377380, Dadar – 09167917984, Andheri – 09833579791, Borivali – 082919 84030, Pune – 09167690141, Nashik – 08796489499, Nagpur - 7045725232, Aurangabad – 08796489499.
Books and Online Programs: Books Mocks Shortcuts eClasses Workshops
Call 09594938931, 07045094141. Or Buy online directly: https://www.cetking.in/shop/

Hence, option B is correct.

Q64)

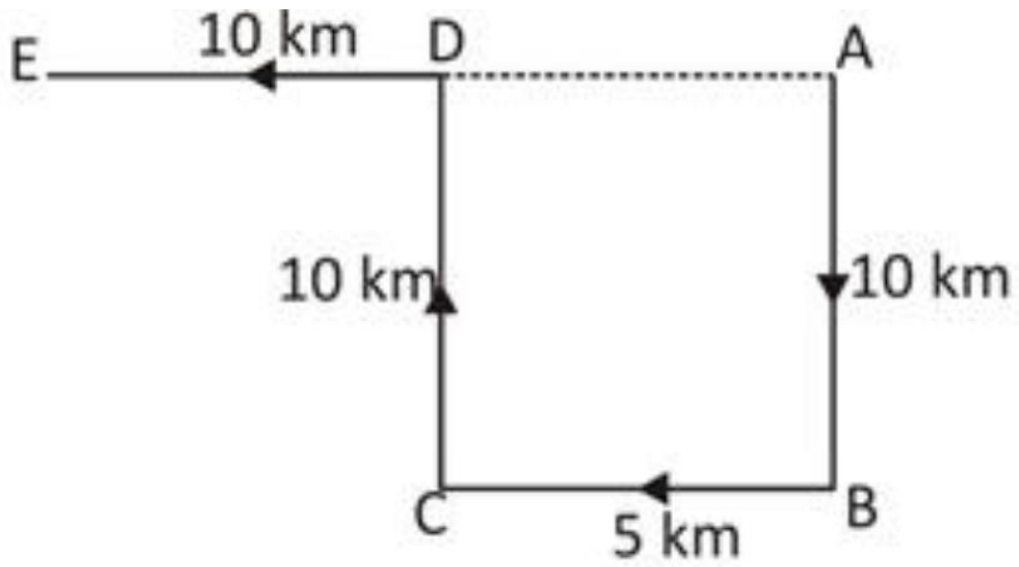

Option C

Clearly, Ravi starts from home at A, moves 10 km south wards up to B, turns right and moves and 5 km up to C, turns right again and moves 10 km up to D and finally turns left and moves 10
km up to E.
Thus his distance from initial position A = AE + DE = BC + DE = (5 + 10) km = 15 km
Hence, option B is correct.
Q65)

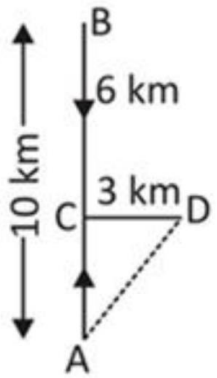

) Option D

Clearly, Kunal moves from A 10 km north-wards up to B, then moves 6 km southwards up to C, turns towards East and walks 3 km up to D. Then, AC = (AB - BC) = (10 – 6) = 4 km. So, Kunal's
distance from the starting point A.

Also, D is to the North-east of A.
Hence, option D is correct

For Books Mocks or Classroom / Online Courses Contact Cetking:
Thane – 09930028086, Vashi – 09820377380, Dadar – 09167917984, Andheri – 09833579791, Borivali – 082919 84030, Pune – 09167690141, Nashik – 08796489499, Nagpur - 7045725232, Aurangabad – 08796489499.
Books and Online Programs: Books Mocks Shortcuts eClasses Workshops
Call 09594938931, 07045094141. Or Buy online directly: https://www.cetking.in/shop/

Q66) Option : C
Explanation:
Bus and Train are different from each other but some travelers travel by bus and some travel by train.

Q67) Option : B
Explanation:
Bonus and Dividend are different from each other. But both these are parts of profit.

Q68) Option : A
Explanation:
All mothers are women and some mothers and some women may be engineers.

Q69) Option : D
Explanation:
Product and Machinery are different from each other but both are found in Factory.

Q70) Option : B
Explanation:
All the three are different professions.
Q71) Option C
Explanation:Except Cashew, all others are fruits.

Q72) Option B
Explanation: Except bicycle rest require fuel.

Q73) Option A
Explanation: Except listening,all other require physical movement.

Q74) Option B
Explanation: Except Hammer, all others are pointed objects.

Q75) Option C
Explanation: Except carbon rest are used in jewelry.
Q76) Option D
Q77) Option C
Q78) Option B
Q79) Option B
Q80) Option D
Q81) Option A
Q82) Option D
Q83) Option C
Q84) Option D
Q85) Option C
Q86) Option D
Q87) Option D

Q88) Option C

For Books Mocks or Classroom / Online Courses Contact Cetking:
Thane – 09930028086, Vashi – 09820377380, Dadar – 09167917984, Andheri – 09833579791, Borivali – 082919 84030, Pune – 09167690141, Nashik – 08796489499, Nagpur - 7045725232, Aurangabad – 08796489499.
Books and Online Programs: Books Mocks Shortcuts eClasses Workshops
Call 09594938931, 07045094141. Or Buy online directly: https://www.cetking.in/shop/

Meaning: Bargained - to negotiate for something, Inundated - covered with water, Groove - a channel or narrow cut making a channel, Clustered - collected
The second clause of the sentence describes the sentence to be of simple past tense. With this, two options **"restricts and groove"** where verb is in its basic form, get cancelled. The verb showing action for flood water cannot be **bargained.** The sentence shows the movement of flood water in rivers. Thus, only **"Inundated"** can be the answer as it defines agricultural fields filled with wate

Q89) Option A
Sol. Fleeting: lasting for a very short time.
Transient: lasting only for a short time; impermanent.
Tranquil: free from disturbance; calm.
Tepid: (especially of a liquid) only slightly warm; lukewarm
Q90) Option C
Sol. Guile: sly or cunning intelligence
Chicanery: the use of deception or subterfuge to achieve one's purpose.
Q91) Option D
Unholy: sinful; wicked.
Venerate: regard with great respect; revere.
Pity: the feeling of sorrow and compassion caused by the sufferings and misfortunes of others.
Pave: cover (a piece of ground) with flat stones or bricks; lay paving over
Q92) Option A
Lax: not sufficiently strict, severe, or careful
Q93) Option D
Vacuum is the correct spelling.
Vacuum: space entirely devoid of matter
Q94) Option A
Knotty is the correct spelling.
Knotty: extremely difficult or complex
Q95) Answer: (C) Despise
Q96) Answer: (A) Disguise
Q97) Answer: (B) Crave
Q98) Answer: (D) Disinclination
Q99) Answer: (A) Hyper-criticism
Q100) Answer: (C) Do what others want you to do
Q101) Answer: (A) Try everything possible
Q102) Answer: (D) Admit defeat
Q103) Answer: (C) To discuss private affairs in public
Q104) Answer: (C) To discuss private affairs in public
Q105) Answer: (D) Stop yourself from saying something
Q106) Answer: (B) Antidote
Q107) Answer: (B) Plaintiff
Q108) Answer: (D) Teetotaller
Q109) Answer: (B) Polygamy
Q110) Answer: (A) Fastidious
Q111) Answer: (A) Judge in him
Correct form: **The judge in him** prevailed upon the father and he sentenced his son to death.

For Books Mocks or Classroom / Online Courses Contact Cetking:
Thane – 09930028086, Vashi – 09820377380, Dadar – 09167917984, Andheri – 09833579791, Borivali – 082919 84030, Pune – 09167690141, Nashik – 08796489499, Nagpur - 7045725232, Aurangabad – 08796489499.
Books and Online Programs: Books Mocks Shortcuts eClasses Workshops
Call 09594938931, 07045094141. Or Buy online directly: https://www.cetking.in/shop/

Q112) Answer: (C) Have rotted away
Correct form: Nine-tenths of the pillar **has rotten away**.
Q113) Answer: (D) No error
Q114) Answer: (B) Aimed to bring about
Correct form: Our efforts are aimed at bringing about a reconciliation.
Q115) Answer: (B) Each have parts to play
Correct form: Ghana, Nigeria and Gambia each have a part to play in the development of Africa.
Q116) Answer: (C) Neither has any merit
Correct form: He is a university professor but of his three sons **none has any merit**.
Q117) Answer: (A) After knowing truth
Correct form: **After knowing the truth,** they took the right decision in the matter.
Q118) Answer: (B) Decide on your next
Correct form: It is time you **decided on your** next course of action.
Q119) Answer: (C) Let him speak
Correct form: He who has suffered most for the cause let him speak.
Q120) Answer: (D) No error
Correct form: N/A
Q121) Answer: (A) Persecution
Q122) Answer: (B) License
Q123) Answer: (C) Irrelevant
Q124) Answer: (B) Alienate
Q125) Answer: (A) Concede
Q126) Answer: B 15 days
Solution:
Total work done by Akash, Sunil and Rakesh in 1 day = {(1/20) + (1/30) + (1/60)} = 1/10
Work done along by Akash in 2 days = (1/20) × 2 = 1/10
Work Done in 3 days (1 day of all three together + 2 days of Akash's work) = (1/10) + (1/10) = 1/5
So, work done in 3 days = 1/5
Time taken to complete the work = 5×3 = 15 days
Q127) Answer: (A) Rs.300
Solution:
Total work done by Samir and Tanvir = {(1/6) + (1/8)} = 7/24
Work done by Amir in 1 day = (1/3) – (7/24) = 1/24
Amount distributed between each of them = (1/6) : (1/8) : (1/24) = 4:3:1
Amount paid to Amir = (1/24) × 3 × 2400 = Rs.300
Q128) Answer: (C) 16 days
Solution:
Let the days taken by Arun to complete the work be x
The ratio of time taken by Arun and Dev = 125:100 = 5:4
5:4 :: 20:x
⇒ x = {(4×20) / 5}
⇒ x = 16
Q129) Answer: (B) 6 days
Solution:

Time taken by A = x days
Time taken by B = x/2 days
Time Taken by C = x/3 days
⇒ {(1/x) + (2/x) + (3/x) = 1/2
⇒ 6/x = 1/2
⇒ x = 12
Time taken by B = x/2 = 12/2 = 6 days
Q130) Answer: (E) 60 days
Solution:
Let the work done by Sonal in 1 day be x
Let the work done by Preeti in 1 day be y
Then, x+y = 1/30 ——— (1)
⇒ 16x + 44y = 1 ——— (2)
Solving equation (1) and (2),
x = 1/60
y = 1/60
Thus, Preeti can complete the entire work in 60 days
Q131) Answer (D) 100 m
Solution:
When Ram meets Shyam for the third time, they together would have covered a Distance of 5d, i.e 5x30m = 150 m.
The ratio of Speed of Ram and Shyam = 2:1, so the total distance travelled by them will also be in the ratio 2:1 as the Time taken is constant.
So the Distance travelled by Ram will be 2/3 x 150= 100 m
Q132) Answer (A) 5 kmph
Solution:
We are given that two thirds of the 6 km was covered at 4 km / hr i.e. 4 km distance was covered at 4 km / hr. Time taken to cover 4 km = 4 km / 4 km / hr = 1 hr = 60 minutes
Time left = 84 – 60 = 24 minutes
Now, the man has to cover remaining 2 km in 24 minutes or 24 / 60 = 0.4 hours
Speed required for remaining 2 km = 2 km / 0.4 hr = 5 km / hr
Q133) Answer (B) 36 kmph
Solution:
When distance travelled is same, then average speed = 2ab / (a+b); (where a and b are two different speeds) therefore,
The Average Speed = Therefore, Average Speed = 2 x 45 x 30 / 45 + 30, solving this we get 36 kmph.
Q134) **ANSWER : (A) 312**

Explanation:

$$\frac{\text{Story books}}{\text{Non-Story books}} = \frac{4}{3}$$

$\therefore$ Non-Story books $= \frac{3}{4}$ x Story books $= \frac{3}{4}$ x 1248 = 936

Let M story books be added. So number of story books = 1248+M

$$\therefore \frac{\text{Story books}}{\text{Non-Story books}} = \frac{5}{3}$$

$$\therefore \frac{1248+M}{936} = \frac{5}{3}$$

$\therefore$ 1248 +M = 1560

$\therefore$ M = 312 = Number of books added

Q135) **ANSWER: (A) Rs. 1280**

Explanation:

Now share of A and B is 2:3

So options B and C are not possible.

Consider Option 1 i.e. **Share of A = Rs. 1280**

$$\frac{\text{Share of A}}{\text{Share of B}} = \frac{2}{3}$$

$\therefore$ **Share of B** $= \frac{3}{2}$ x A's Share $= \frac{3}{2}$ x 1280 = **Rs. 1920**

Similarly B:C = 4:5

$\therefore$ **Share of C** $= \frac{5}{4}$ x B's Share $= \frac{5}{4}$ x 1920 = **Rs. 2400**

Similarly C:D = 6:7

$\therefore$ **Share of D** $= \frac{7}{6}$ x C's Share $= \frac{7}{6}$ x 2400 = **Rs. 2800**

TOTAL = Rs. 8400

Total is Rs. 8400 so **answer is Option A i.e. Rs. 1280**

Q136) **ANSWER: (A) 35 years**

Explanation:

Approach 1 – Direct Observation

For this sum, ratio of age of father to son is 7:2

Father's age should be divisible by 7.

Only 35 is divisible by 7 **so answer is Option A i.e. 35 years**

We can confirm it by checking conditions after 10 years too.

Approach 2 – By solving

Let the common factor be K

So the present ages of father and son will be 7K and 2K

After 10 years, their ages will be 7K+10 and 2K+10 years respectively

$\therefore \frac{7K+10}{2K+10} = \frac{9}{4}$

$\therefore 28K+40 = 18K + 90$

$\therefore K = 5$

∴ Father's present age = 7k = 35 years

Q137) **ANSWER: (A) 8**

Explanation:

Let the common factor be k.

Hence, the number of articles of type P, Q and R will be 3K, 2K and 3K respectively

Also,

Unit price of article x Number of articles = Total amount for the articles

$\therefore 300 \times 3K + 180 \times 2K + 120 \times 3K = 6480$

$\therefore K = 4$

∴ Number of articles of Type Q = 2K = 8

Q138) **ANSWER: (D) 4:3**

Explanation:

Let initially money with Ajay be A and with Raj be R

So, **A+R = 1050**

Also, Money is taken from Ajay, so,

A-150 = R

∴A-R = 150

Adding both equations,

2A = 1200

∴A = Rs. 600 = Initial money with Ajay

∴ R = 1050-150 = Rs. 450 = Initial money with Raj

$\therefore \frac{\text{Amount with Ajay}}{\text{Amount with Raj}} = \frac{600}{450} = \frac{4}{3}$

Explanation:

Let initially money with Ajay be A and with Raj be R

So, **A+R = 1050**

Also, Money is taken from Ajay, so,

A-150 = R

∴A-R = 150

Adding both equations,

2A = 1200

∴A = Rs. 600 = Initial money with Ajay

∴ R = 1050-150 = Rs. 450 = Initial money with Raj

$$\therefore \frac{\textbf{Amount with Ajay}}{\textbf{Amount with Raj}} = \frac{600}{450} = \frac{4}{3}$$

Q139) **ANSWER: (D) 42 years**

Explanation:

Let present age of Umesh = U years,

Mahesh = M years and Reena = R years

We know, U = 7R and M = 6R

Also after 6 years,

U + 6 = 4(R+6)

7R+6 = 4R + 24

∴ R = 6 years = Present age of Reena.

Present age of Umesh = 7R = 7 x 6 = **42 years**

Q140) **ANSWER: (B) 83 years**

Explanation:

Let, Ajay's age = A;

So, **Rohan's age** will be = 5 times Ajay's = **5A years**

Also, Rohan's age = $\frac{7}{18}$ of Meena's age

∴ **Meena's age** = $\frac{18}{7}$ of Rohan's age = $\frac{18}{7}$ x 5A = $\frac{\mathbf{90A}}{\mathbf{7}}$ **years**

Ajay's age + Rohan's age + Meena's age = 132 ⟶ **Given**

∴ A + 5A + $\frac{90A}{7}$ = 132 years

∴ 7A + 35A + 90A = 132 x 7 ⟶ Multiply by 7 on both sides

∴ A = 7 years = Ajay's age

Meena's age = $\frac{90A}{7}$ = **90 years**

Ajay is (90-7 = 83) years younger than Meena

Q141) **ANSWER: (C)27 years**

Explanation:

Total age of 10 students and their teacher = 11 x 15 = 165 years.

Total age of first 7 students = 7 x 15 = 105 years

Total age of 3 students = 3 x 11 = 33 years

∴ Total age of 10 students = 105 + 33 = 138 years

Age of their teacher = 165 – 138 = 27 years

Q142) **ANSWER : (A) 29 years**

Explanation:

$$\text{Average age of Ram and Shyam} = \frac{\text{Ram's age + Shyam's age}}{2} = 65$$

$$\therefore \text{Ram's age + Shyam's age} = 130$$

$$\text{Average age of Ram, Shyam \& John} = \frac{\text{Ram's age + Shyam's age + John's age}}{3} = 53$$

$$\therefore \frac{130 + \text{John's age}}{3} = 53$$

$$\therefore \textbf{John's age} = \textbf{29 years}$$

Q143) **ANSWER: (C)12:23**

Explanation:

13 years ago,

Nina's age = Nina's present age – 13 = 37-13 = 24 years

Aman's age = Aman's present age – 13 = 59-13 = 46 years

$$\therefore \frac{\text{Nina's age}}{\text{Aman's age}} = \frac{24}{46} = \frac{12}{23} = \mathbf{12:23}$$

Q144) Correct Option: (A)

Let two numbers be x and y

We are given that, sum of two numbers x + y = 31 and product = xy = 240

Therefore,

$x - y = (x + y)^2 - 4xy$

Substituting the values, we get

$x - y = (31)^2 - 4 \times y$

$= 961 - 960$

$= 1$

$= 1$

The required difference between the numbers is 1.

Q145) Correct Option: (c)

Let the three numbers be x, y and z.

Given: Sum of squares of three numbers is 138 and sum of their products taken two at a time is 131

Therefore,

$x^2+y^2+z^2=138$

$xy+yz+zx=131$

Formula: $(a + b + c)^2 = a^2 + b^2 + c^2 + 2 (ab + bc + ca)$

This formula can be used to easily find the sum of three numbers. Substituting the values, we get

$(x + y + z)^2 = x^2 + y^2 + z^2 + 2 (xy + yz + zx)$

$(x + y + z)^2 = 138 + 2(131)$

$(x + y + z)^2 = 400$
Hence, $(x + y + z) = 20$
Q146) Correct Option: (c)

Let the numbers be x, x +2, and x + 4
Hence, sum of these numbers = (average x no. of numbers) = (18 x 3) = 54
$x + (x + 2) + (x + 4) = 54$
$3x = 48$
$x = 16$
Largest number = $(x + 4) = (16 + 4) = 20$
Q147) Correct Option: (B)
Let the unknown number be x.
5 times a positive number = 5x
5 times a positive number is less than its square by 24
$x^2 - 5x = 24$
$x^2 + 3x - 8x - 24$
$x(x + 3) - 8(x + 3)$
$(x - 8)(x + 3)$
$x = 8$
8 is the required integer.
Q148) Correct Option: (A)

Read the question breaking stepwise and understand given parameters.

1) Let the fraction be $\frac{a}{b}$

2) Sum of numerator and denominator=a+b=30-----(1)
3) 2 is added to numerator and 2 is subtracted from denominator. Hence,
$\frac{a + 2}{b - 2} = \frac{2}{3}$
3(a+2)=2(b-2)
Solving, we get
3a+6=2b-4
3a-2b=-10-----(2)
Solve equations (1) and (2), we get
a = 10 and b = 20
Therefore, the fraction $= \frac{10}{20} = \frac{1}{2}$
Q149) Correct Option: (c)

Let two numbers be x and y.
It is given that, 8 % of x = 10 % of y
Therefore,
$x = \frac{10}{8} y = \frac{5}{4} y$
Difference between two numbers $(x - y) = 1550$
Substituting the value of x, we get
$5 - y = 1550$

4

$\frac{y}{4} = 1550$

$y = 1550 \times 4 = 6200$

$x = \frac{5}{4} \times 6200 = 7750$

The two numbers whose difference is 1550 are 6200 and 7750.

Q150) Correct Option: (B)

The sum of 2 % of P and Sum of 2% of Q is two-third of the sum of 2 % of P and 6 % of Q.
This sentence means that,

$2\% \text{ of } P + 2\% \text{ of } Q = \frac{2}{3}(2\% \text{ of } P + 6\% \text{ of } Q)$

$\frac{2}{100}P + \frac{2}{100}Q = \frac{2}{3}\left(\frac{2}{100}P + \frac{6}{100}Q\right)$

$\frac{1}{50}P + \frac{1}{50}Q = \left(\frac{1}{75}P + \frac{1}{25}Q\right)$

$\left[\frac{1}{50} - \frac{1}{75}\right]P = \left[\frac{1}{25} - \frac{1}{50}\right]$

$\frac{1}{150}P = \frac{1}{50}Q$

$\frac{P}{Q} = \frac{150}{50} = \frac{3}{1}$

Q151) Correct Option: (D)

Let the number be x.
It is given that, 50 % of a number is 18, less than two-third of that number. This means that,

$\frac{2}{3}x - (50\% \text{ of } x) = 18$

$\frac{2}{3}x - \frac{50}{100}x = 18$

$50x = 5400$

$x = 108$

Q152) Correct Option: (B)

We have to calculate the gain in 2 years.

1) In case of Suresh

$S.I. \frac{10000 \times 4 \times 2}{100} = \text{Rs. } 800$

2) In case of Ramesh

$S.I. \frac{10000 \times 6 \times 2}{100} = \text{Rs. } 1200$

For Books Mocks or Classroom / Online Courses Contact Cetking:
Thane – 09930028086, Vashi – 09820377380, Dadar – 09167917984, Andheri – 09833579791, Borivali – 082919 84030, Pune – 09167690141, Nashik – 08796489499, Nagpur - 7045725232, Aurangabad – 08796489499.
Books and Online Programs: Books Mocks Shortcuts eClasses Workshops
Call 09594938931, 07045094141. Or Buy online directly: https://www.cetking.in/shop/

Suresh has a pay a simple interest of Rs. 80 to the person from whom he borrowed Rs. 1000 and Ramesh has to pay Rs. 120 to Suresh.
Hence, gain in 2 years = 1200 – 800 = Rs. 400

But we are asked to find gain of Suresh per year. Therefore,
Gain in 1 year = 400 / 2 = Rs. 200
Q153) Correct Option: (D)

Hint: If sum of money becomes (z times) in (T) years at simple interest, then rate of interest (R) can be calculated using the formula:

$$\text{Rate of Interest (R) \%} = \frac{100\,(z-1)}{T}$$

Here, principal amount is not given.
Hence, we can directly use the trick to calculate the rate of interest.

$$\text{Rate of Interest (R) \%} = \frac{100\,(2-1)}{20}$$

Rate of Interest (R) %=5 % p.a.

Alternate solution
Let Principle = P, then S.I. = P

$$P = \frac{(P \times R \times T)}{100}$$

$$R = \frac{(P \times 100)}{(P \times T)} = \frac{100}{20} = 5\ \%\ \text{p.a.}$$

Q154) Correct Option: (D)

Hint: If population of a city is P1 and it increases by R % annually, then population after n years is given by:

$$P_2 = P_1\left[1 + \frac{R}{100}\right]^n$$

Solution:
We are given that, the population of a city increases 5 % annually but decreases by ¼ % due to emigration.
Assume original population of the city = 100
1) Increase in population = 5 %
2) Decrease in population due to emigration = ¼ %
Hence, net annual increase = 5 % - ¼ % = 19/4 %
Therefore,

$$\text{Population in 3 years} = P_2 = P_1\left[1 + \frac{R}{100}\right]^n$$

$$= 100\left[1 + \frac{19}{4 \times 100}\right]^3$$

$$= 100 \times \left[419\right]^3$$

400
=114.93
Population after 3 years will be 114.93 and at present it is 100. Therefore,
Increase in population = 114.93 – 100 = 14.93 %

Q155) Correct Option: (B)

Hint:

Cost Price $= \frac{100}{(100 - \text{Loss}\%)} \times$ S.P.

We are given that,
S.P. = Rs. 200 and loss = 20

Cost Price $= \frac{100}{(100 - 20)} \times 200$

Cost Price $= \frac{100}{80} \times 200$

Cost Price = Rs. 250

Q156) Correct Option: (A)

We are given selling price = Rs. 580 and expected profit of 15 %
Therefore, we can easily solve this numerical, considering basic formulae of profit and loss.
Let cost price = x
Selling price = C.P. + Profit
S.P. = C.P. + (15% of C.P.) ---------- (We know that profit is gained on cost price)
580 = x + (0.15 x)
580 = 1.15 x
Therefore,
x = 504.347
Cost Price = Rs. 504.35
Now, we have the cost price and hence,
Profit = S. P. – C.P. = 580 – 504.35 = Rs. 75.65
The trader gets a profit of Rs. 75.65

Q157) Correct Option: (c)

1) Find cost price

Let C.P. of book = x and S.P. = Rs. 450
S.P. of book = C.P. – (10% of C.P.)
S.P. = x – (0.10x)
450 = 0.9 x
x i.e cost price = Rs. 500

2) Find Selling Price to gain 10 %.

Now, we are asked to find selling price to gain 10% profit.

For Books Mocks or Classroom / Online Courses Contact Cetking:
Thane – 09930028086, Vashi – 09820377380, Dadar – 09167917984, Andheri – 09833579791, Borivali – 082919 84030, Pune – 09167690141, Nashik – 08796489499, Nagpur - 7045725232, Aurangabad – 08796489499.
Books and Online Programs: Books Mocks Shortcuts eClasses Workshops
Call 09594938931, 07045094141. Or Buy online directly: https://www.cetking.in/shop/

Hint:

$$\text{Selling Price} = \frac{(100 + \text{Gain\%})}{100} \times \text{C.P.}$$

$$\text{Selling Price} = \frac{(100 + 10)}{100} \times 500$$

$$\text{Selling Price} = \frac{(110)}{100} \times 500$$

Therefore, selling Price = Rs. 550

Q158) Correct Option: (c)

Here, selling price of 10 m cloth is obtained as profit.
Profit of 10 m cloth = (S.P. of 30 m cloth) – (C.P. of 30 m cloth)
Selling price of 20 m cloth = Selling Price of 30 m of cloth
Let cost of each metre be Rs. 100.
Therefore, cost price of 20 m cloth = Rs. 2000 and S.P. of 20 m cloth = Rs. Rs. 3000

$$\text{Profit\%} = \frac{10}{20} \times 100 = 50\%$$

Profit of 50 % was made by the merchant.
Q159) Correct Option: (c)

Hint:

$${}^{n}P_{r} = \frac{n!}{(n-r)!}$$

Here n = 50 and r = 2

$$\frac{50!}{(50-2)!} = \frac{50 \times 49 \times 48}{48!} = 50 \times 49 = 2450$$

Value of ${}^{50}P_2 = 2450$
Q160) Correct Option: (D)

Hint:
The word 'DELHI' contains 5 letters
Therefore, required number of words = ${}^{5}P_5 = 5! = (5 \times 4 \times 3 \times 2 \times 1) = 120$
120 words can be formed by using letters of the word 'DELHI'

Q161) Correct Option: B
The ratio of minimum production to maximum production in different companies are as follows:

Comp. Min Max Ratio

A → 40 : 60 ⇒ 2 : 3

B → 40 : 70 ⇒ 4 : 7

C → 30 : 40 ⇒ 6 : 7

D → 40 : 80 ⇒ 4 : 7

E → 50 : 90 ⇒ 8 : 9

F → 30 : 45 ⇒ 2 : 3

Only twice minimum production and maximum production have the ratio of 2 : 3.

Hence, option B is correct.

Q162) Correct Option: B
Average production in the year 2001 –

$\Rightarrow \frac{60 + 60 + 40 + 80 + 50 + 40}{6}$

$\Rightarrow \frac{330}{6} \Rightarrow 55.$

Average production in the year 2002 –

$\Rightarrow \frac{40 + 70 + 35 + 70 + 90 + 45}{6}$

$\Rightarrow \frac{350}{6} \Rightarrow 58.3$

Difference ⇒ 58.3 - 55 = 3.3.

Hence, option B is correct.

Q163) Correct Option: C
Total production of A type company -

⇒ 50 + 60 + 40 ⇒ 150

Total production of E type company -

⇒ 80 + 50 + 90 ⇒ 220

According to question

$\frac{150}{220} \times 100 \Rightarrow \frac{750}{11} \Rightarrow 68.18$

Hence, option C is correct.
Q164) Correct Option: B

For Books Mocks or Classroom / Online Courses Contact Cetking:
Thane – 09930028086, Vashi – 09820377380, Dadar – 09167917984, Andheri – 09833579791, Borivali – 082919 84030, Pune – 09167690141, Nashik – 08796489499, Nagpur - 7045725232, Aurangabad – 08796489499.
Books and Online Programs: Books Mocks Shortcuts eClasses Workshops
Call 09594938931, 07045094141. Or Buy online directly: https://www.cetking.in/shop/

Average production of A, D & E

$\frac{150 + 190 + 220}{3} \Rightarrow \frac{560}{3}$

Average production of B, C & F

$\frac{170 + 105 + 115}{3} \Rightarrow \frac{390}{3} \Rightarrow 130$

According to question –

$\frac{(560/3)}{130} \times 100$

$\Rightarrow \frac{56000}{390}$

$\Rightarrow 143.58\% \approx 144\%$

Hence, option B is correct.

Q165) Correct Option: D

Total production -

A → 150

B → 170

C → 105

D → 190

E → 220

F → 115

Average of three highest production which is clearly of company B, D and E

$= \frac{170 + 190 + 220}{3}$

= 193.34 ⇒ 193 lakh tonnes

Hence, option D is correct.

Q166) Correct Option: E

Average value of imports in the year 1994, 1995 and 1997 -

$\frac{250 + 225 + 275}{3} = \frac{750}{3} = 250$

Value of exports in 1996 — 450

According to question —

$\frac{450}{250} \times 100 = 180\%$.

Hence, option E is correct.
Q167) Correct Option: E
$\frac{350}{250} \times 100 = 140\%$

Hence, option E is correct.
Q168) Correct Option: A
Average of imports
$= \frac{75 + 150 + 250 + 225 + 350 + 275}{6}$

$= \frac{1325}{6} = 220.83$

Average of Exports
$= \frac{150 + 200 + 350 + 325 + 450 + 350}{6}$

$= \frac{1825}{6} = 304.16$

Difference = 304.16 - 220.83
$= 83.33 \approx 85$.

Hence, option A is correct.

Q169) Correct Option: E
1994, 1995 and 1996
The difference between the value of export and import in different years are:

1992 — 150 – 75 = 75
1993 — 200 – 150 = 50
1994 — 350 – 250 = 100
1995 — 325 – 225 = 100
1996 — 450 – 350 = 100
1997 — 350 – 275 = 75

In the year 1994, 1995 and 1996 the difference between export and import is 100 cr.

Hence, option E is correct.

Q170) Correct Option: E

For Books Mocks or Classroom / Online Courses Contact Cetking:
Thane – 09930028086, Vashi – 09820377380, Dadar – 09167917984, Andheri – 09833579791, Borivali – 082919 84030, Pune – 09167690141, Nashik – 08796489499, Nagpur - 7045725232, Aurangabad – 08796489499.
Books and Online Programs: Books Mocks Shortcuts eClasses Workshops
Call 09594938931, 07045094141. Or Buy online directly: https://www.cetking.in/shop/

$\frac{450 - 325}{325} \times 100 = 38.46\%$

Hence, option E is correct.
Q171) Correct Option: B
Energy used for others purpose = 20°

Total Energy used for 4 major areas = 110° + 105° + 45° + 80° = 340°

∴ Required percentage
$= \frac{20}{340} \times 100 = 5.88\% \approx 6\%$

Hence, option B is correct.
Q172) Correct Option: B
As per the given data given difference between energy used for domestic purpose and other purposes = 45° - 20° = 25°

Now, 360° is equivalent to 600 million tonnes

Then, $25° = \frac{600}{360} \times 25$

= 41.67 million tonnes

Hence, option B is correct.
Q173) Correct Option: C
The difference between fuel consumption of Industry and transport in degrees = 110° - 80° = 30°

Now, As 360° = 600 million tonnes

Then, $30° = \frac{600}{360} \times 30 = 50$ million tonnes

Hence, option C is correct.

Q174) Correct Option: A
Electricity consumed = 105°
Let's assume the total energy requirment be x million tonnes

Then, 105° : 350 :: 360° : x

$\therefore\ x = \frac{350 \times 360°}{105} = 1200$ million tonnes

∴ Additional energy required = 1200 - 600 = 600 million tonnes

For Books Mocks or Classroom / Online Courses Contact Cetking:
Thane – 09930028086, Vashi – 09820377380, Dadar – 09167917984, Andheri – 09833579791, Borivali – 082919 84030, Pune – 09167690141, Nashik – 08796489499, Nagpur - 7045725232, Aurangabad – 08796489499.
Books and Online Programs: Books Mocks Shortcuts eClasses Workshops
Call 09594938931, 07045094141. Or Buy online directly: https://www.cetking.in/shop/

Hence, option A is correct.

Q175) Correct Option: E
Given, 1 tonne of coal = 0.75 tonnes of oil

∴ 600 million tonnes = 0.75 × 600 = 450 million tonnes

Now, consumption of oil in industry —

$\frac{110}{360} \times 450 = 137.5$ million tonnes

Hence, option E is correct.
Q176) Option D
Q177) Option B
Q178) Option C
Q179) Option C
Q180) Option D
Q181) Option B
Q182) Option D
Q183) Option D
Q184) Option B
Q185) Option A
Q186) Option D
Q187) Option C
Q188) Option D
Q189) Option D
Q190) Option B
Q191) Option C
Q192) Option A
Q193) Option A
Q194) Option B
Q195) Option C
Q196) Option C Explanation:

So, when a cube is formed by folding the sheet shown in fig. (X), then 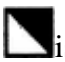 is one of the faces of the cube. However, the cube in fig. (1) has two such faces and fig. (4) has a face which is completely shaded. So, these two cubes cannot be formed. Hence, only the cubes in figures (2) and (3) can be formed.

Q197) Option A Explanation:
So, when the sheet shown in fig. (X) is folded to form a cube then one of the two half-shaded faces lies opposite to one of the blank faces and the other half-shaded face lies opposite to another blank face. The two remaining blank faces lie opposite to each other. Thus, both the cubes shown in figures (1).and (4) can be formed when the sheet shown in fig. (X) is folded. Also, though the cubes shown in figures (2) and (3) have faces that can appear adjacent to each

For Books Mocks or Classroom / Online Courses Contact Cetking:
Thane – 09930028086, Vashi – 09820377380, Dadar – 09167917984, Andheri – 09833579791, Borivali – 082919 84030, Pune – 09167690141, Nashik – 08796489499, Nagpur - 7045725232, Aurangabad – 08796489499.
Books and Online Programs: Books Mocks Shortcuts eClasses Workshops
Call 09594938931, 07045094141. Or Buy online directly: https://www.cetking.in/shop/

other but the cube formed by folding the sheet in fig. (X) cannot be rotated to form either of the two. Hence, the cubes in figures (2) and (3) cannot be formed.

Q198) Option D Explanation:
Therefore, when this figure is folded to form a cube then the face bearing six dots will lie opposite the face bearing three dots.

Q199) Option A Explanation:
. So, when the sheet shown in fig. (X) is folded to form a cube then the two half-shaded faces lie opposite to each other, the face bearing a circle lies opposite to one of the two blank faces and the two remaining blank faces lie opposite to each other. Therefore, the cubes shown in fig. (4) which has the two half-shaded faces adjacent to each other, cannot be formed by folding the sheet shown in fig. (X). Also, the cube shown in fig. (2) has the face bearing a circle adjacent to two blank faces. This is not possible since there is one blank face opposite to the circle and one blank face opposite to the third blank face. Hence, only the cubes in figures (1) and (3) can be formed.

Q200) Option D Explanation:
The fig. (X) is similar to Form II. So, when a cube is formed by folding the sheet shown in fig. (X), then the two half-shaded faces lie opposite to each other and one. of the three blank faces appears opposite to the face bearing a dot. Clearly, each one of the four cubes shown in figures (1), (2), (3) and (4) can be formed by folding the sheet shown in fig. (X).

For Books Mocks or Classroom / Online Courses Contact Cetking:
Thane – 09930028086, Vashi – 09820377380, Dadar – 09167917984, Andheri – 09833579791, Borivali – 082919 84030, Pune – 09167690141, Nashik – 08796489499, Nagpur - 7045725232, Aurangabad – 08796489499.
Books and Online Programs: Books Mocks Shortcuts eClasses Workshops
Call 09594938931, 07045094141. Or Buy online directly: https://www.cetking.in/shop/